Science

Animals Including Humans

Meet Quizby!

Can you spot me in the Lesson Presentation?

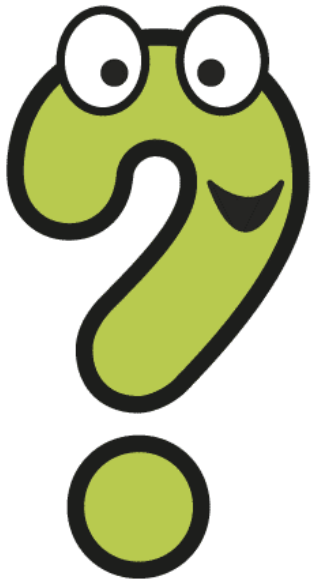

The questions that appear will help you to think about the key learning throughout the lesson.

twinkl.com

Animals Including Humans

The Human Body

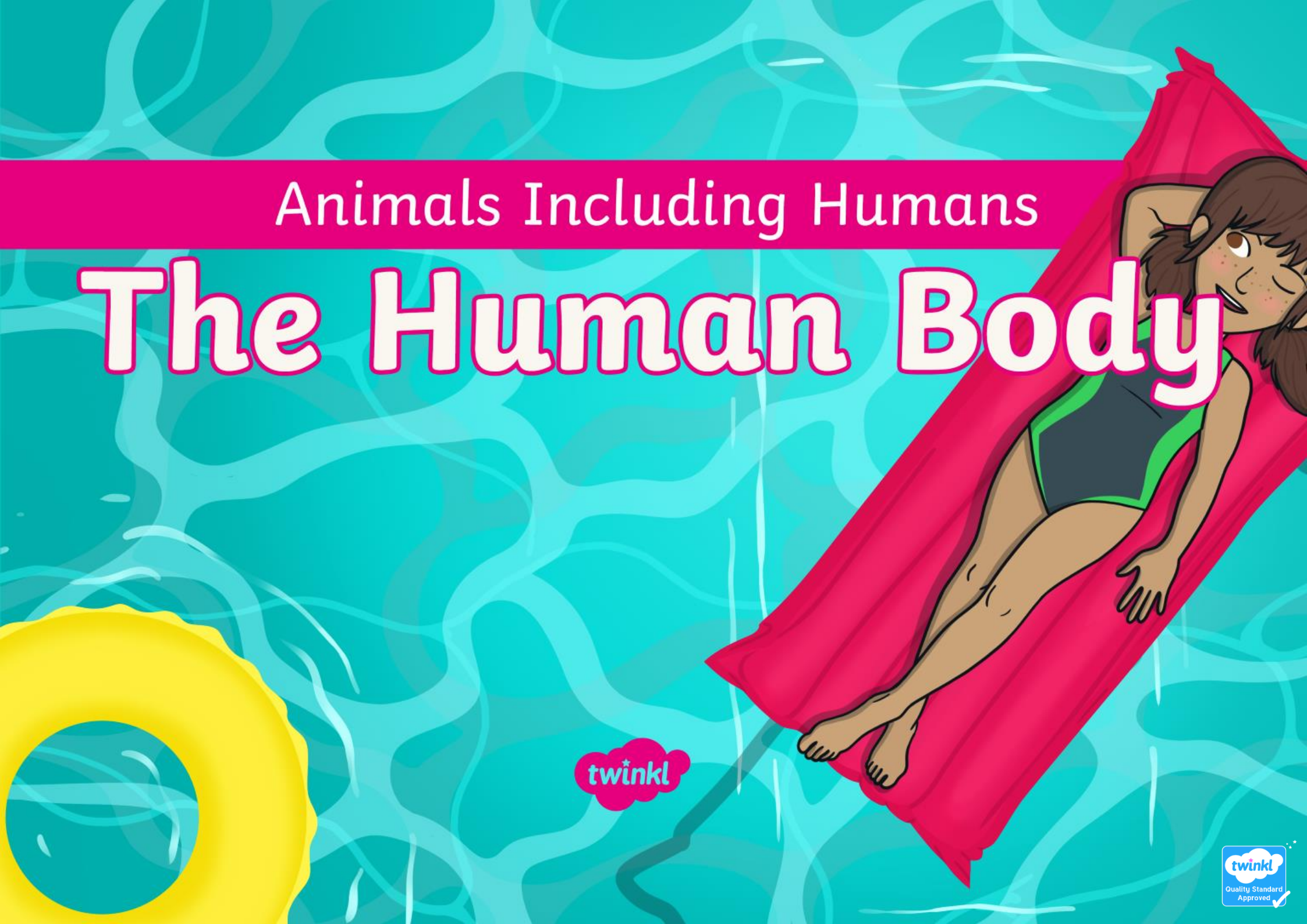

twinkl

twinkl Quality Standard Approved

Aim

- To name, identify and label the parts of the human body.

Success Criteria

- I can name parts of the human body.
- I can identify parts of the body.
- I can label a diagram to show parts of the body.

twinkl.com

Remember It

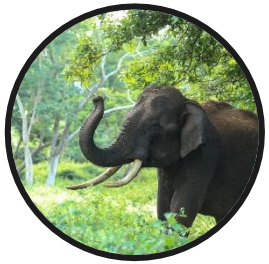

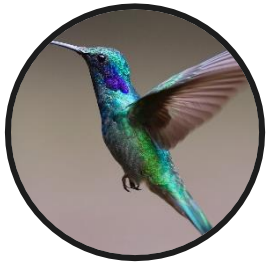

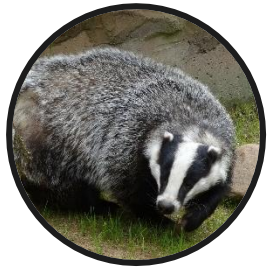

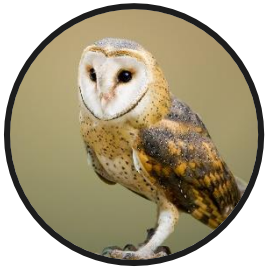

Whole Class

Can you sort these animals by the groups they belong to?

Birds	Mammals

twinkl.com

Remember It

Whole Class

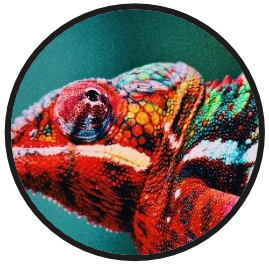

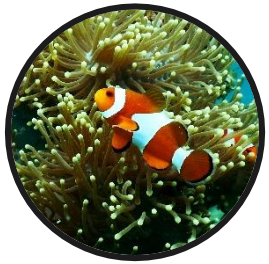

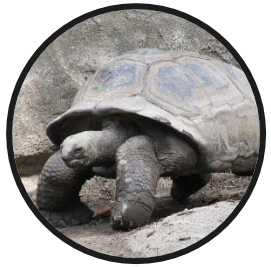

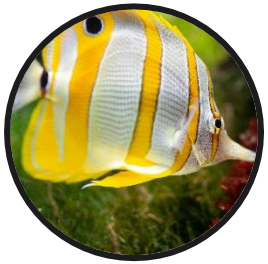

Can you sort these animals by the groups they belong to?

Fish	Reptiles

twinkl.com

Remember It

Can you sort these animals by the groups they belong to?

Carnivore	Herbivore	Omnivore

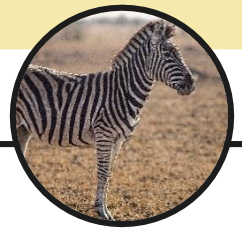

I eat grass and other plants.

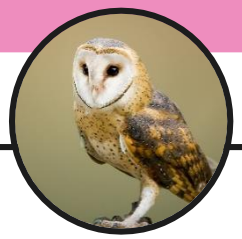

I eat other animals such as mice, insects and spiders.

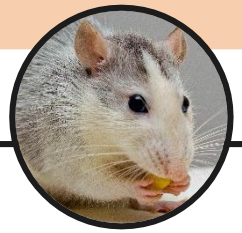

I eat fruit, seeds, nuts as well as other animals.

twinkl.com

Simon Says

Whole Class

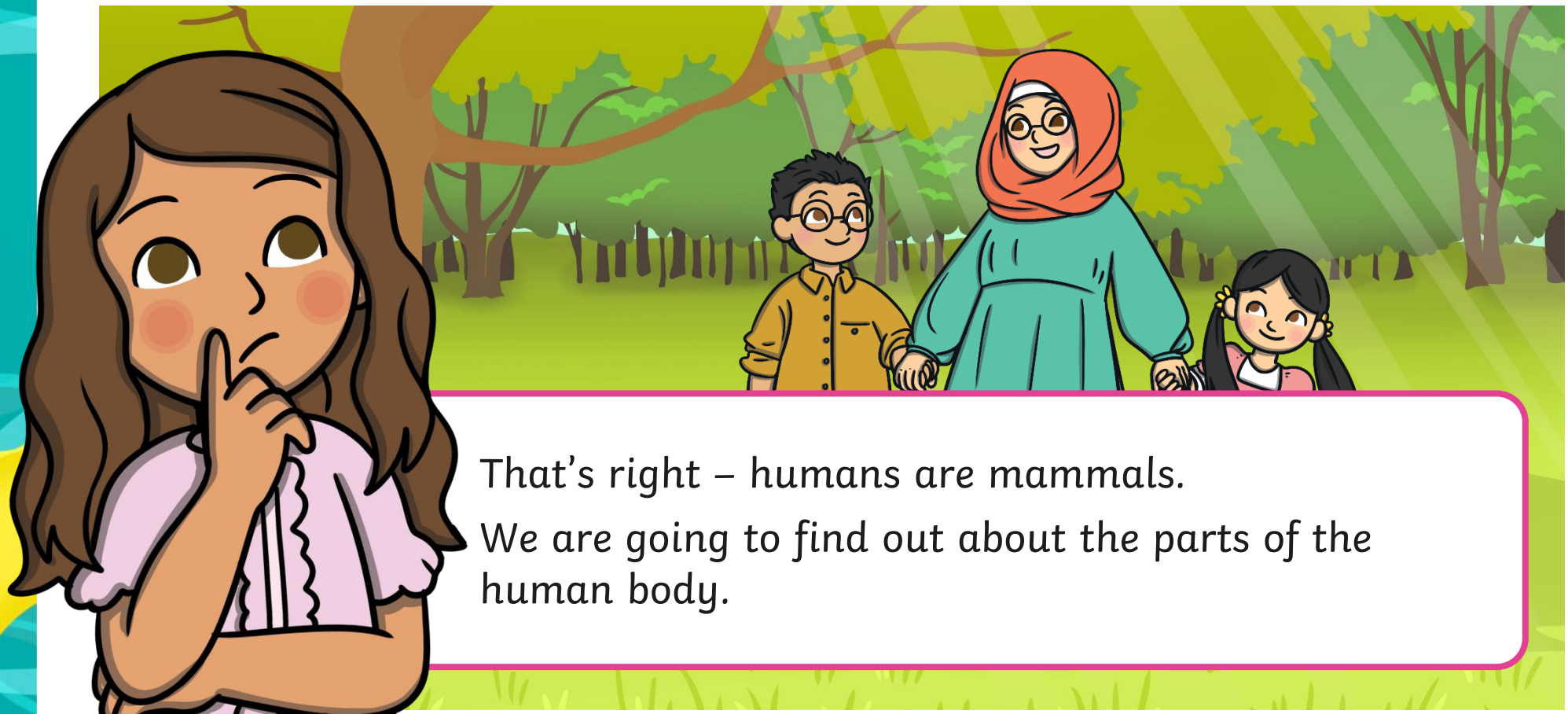

Can you remember what animal group humans belong to?

That's right – humans are mammals.

We are going to find out about the parts of the human body.

twinkl.com

Simon Says

Whole Class

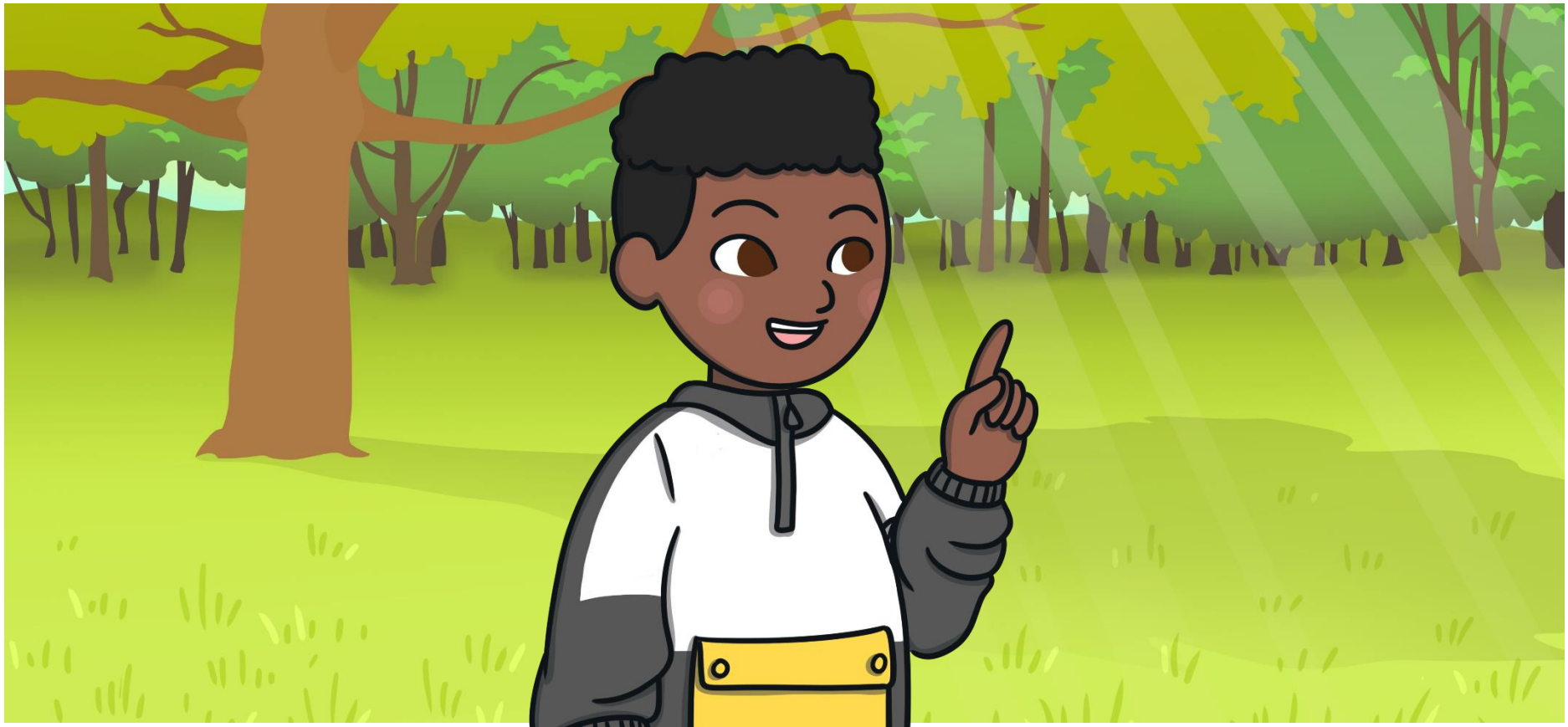

We are going to play Simon Says.
Listen carefully to the instructions.

twinkl.com

Humans

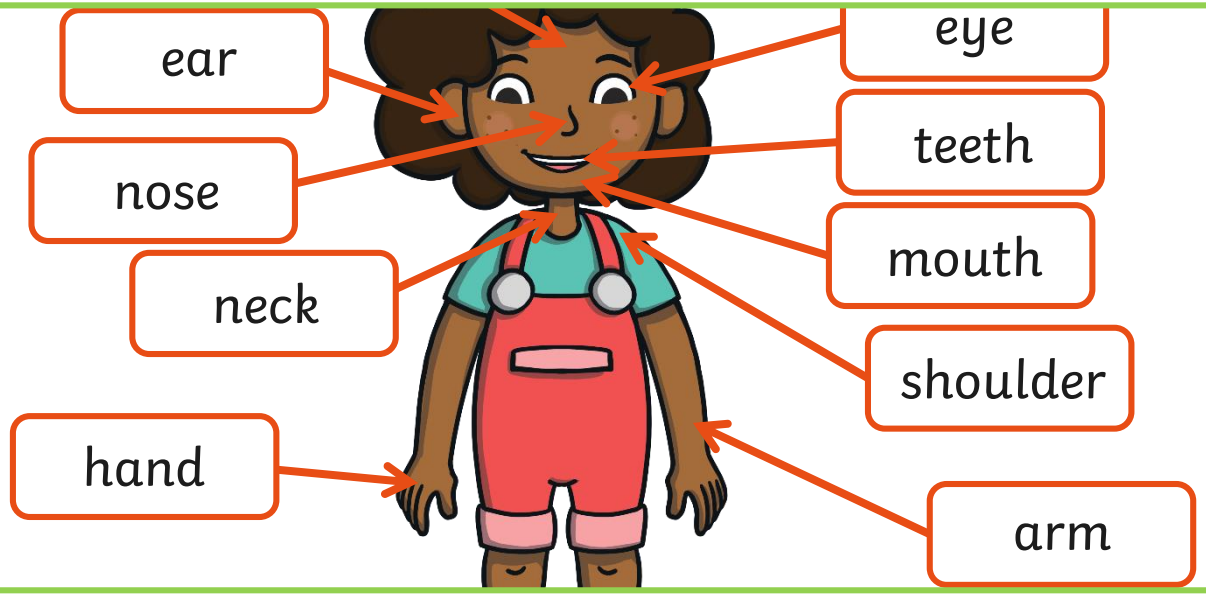

Our body is made up of lots of different parts.

Can you help to name the body parts?

Can you name any other parts?

twinkl.com

Humans

Each part of your body has its own special job to do.
What do you think the job of each of these body parts is?

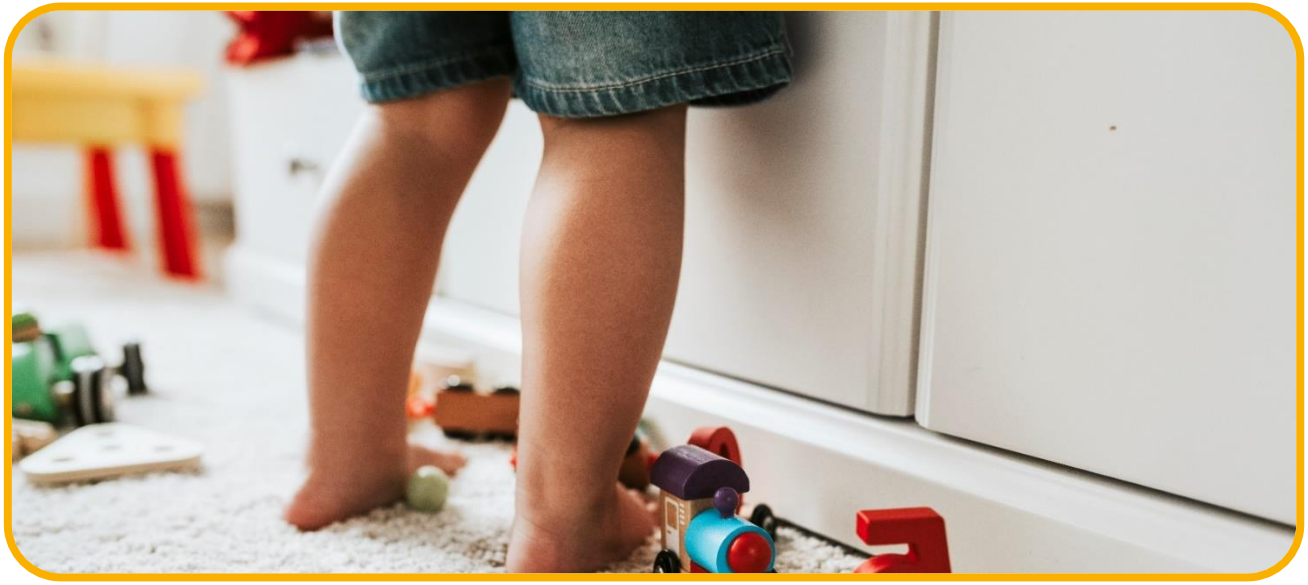

These are legs.

What is the job of your legs?

twinkl.com

Humans

Each part of your body has its own special job to do.
What do you think the job of each of these body parts is?

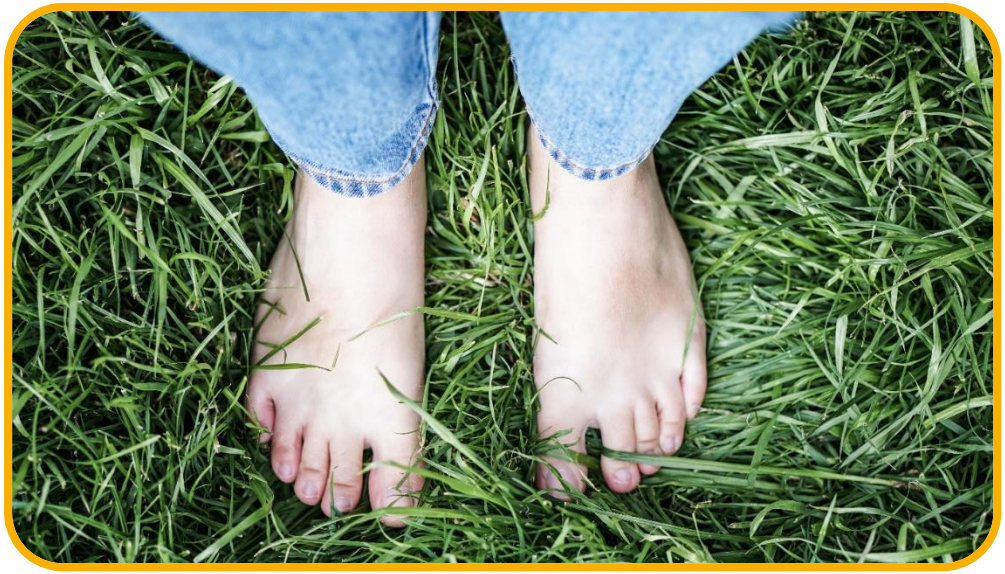

These are feet.

What is the job of your feet?

twinkl.com

Humans

Each part of your body has its own special job to do.
What do you think the job of each of these body parts is?

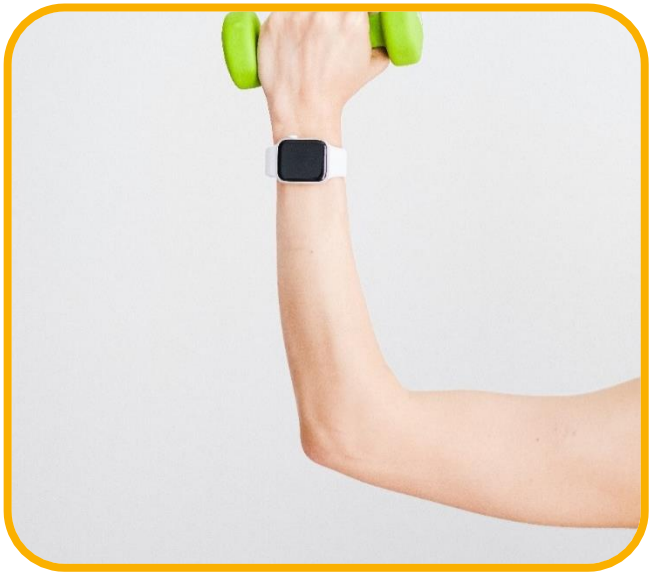

This is an arm.

What is the job of your arms?

twinkl.com

Humans

Each part of your body has its own special job to do.

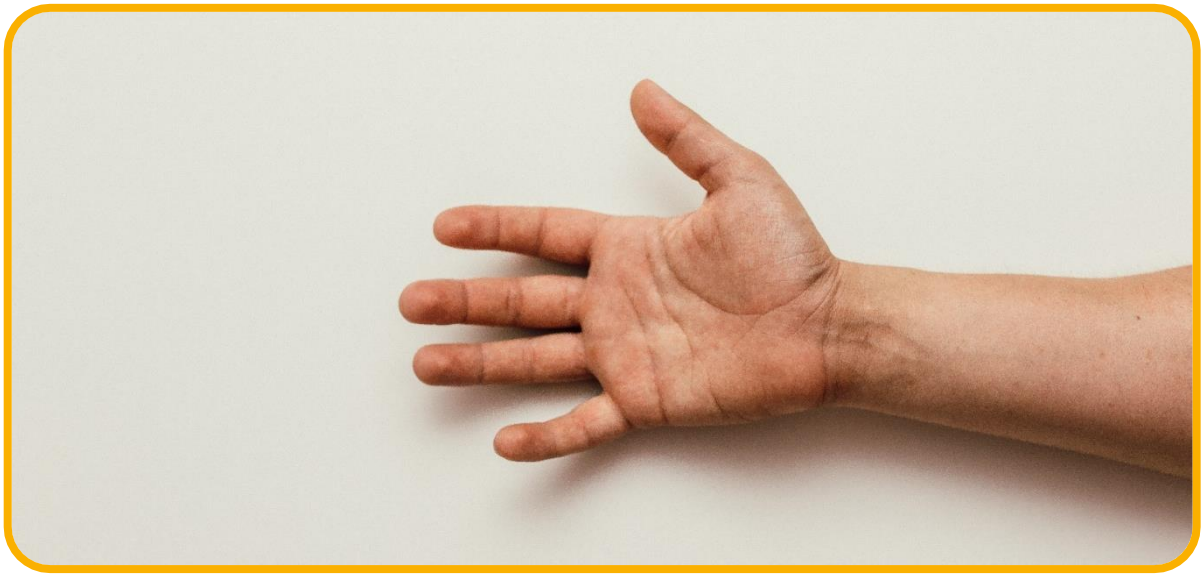

What do you think the job of each of these body parts is?

This is a hand.

What is the job of your hands?

twinkl.com

Humans

Each part of your body has its own special job to do.

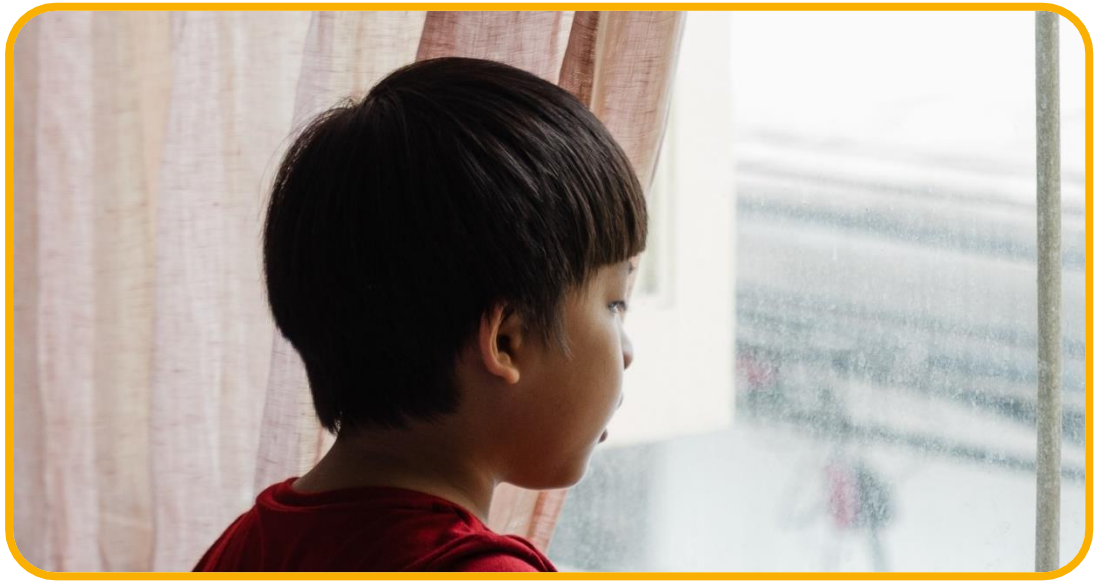

What do you think the job of each of these body parts is?

This is a head.

What is the job of your head?

twinkl.com

Humans

Each part of your body has its own special job to do.

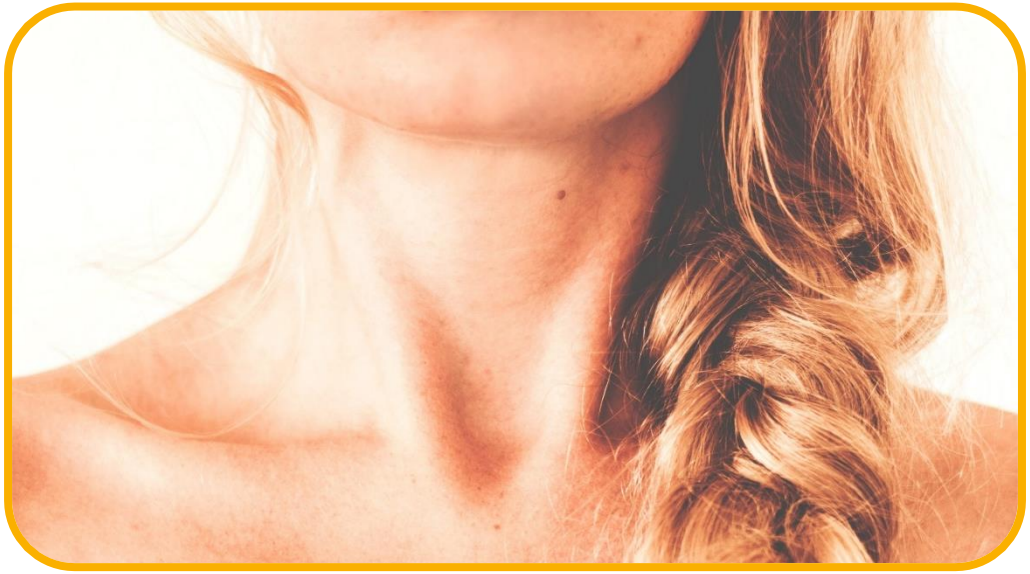

What do you think the job of each of these body parts is?

This is a neck.

What is the job of your neck?

twinkl.com

Humans

Each part of your body has its own special job to do.

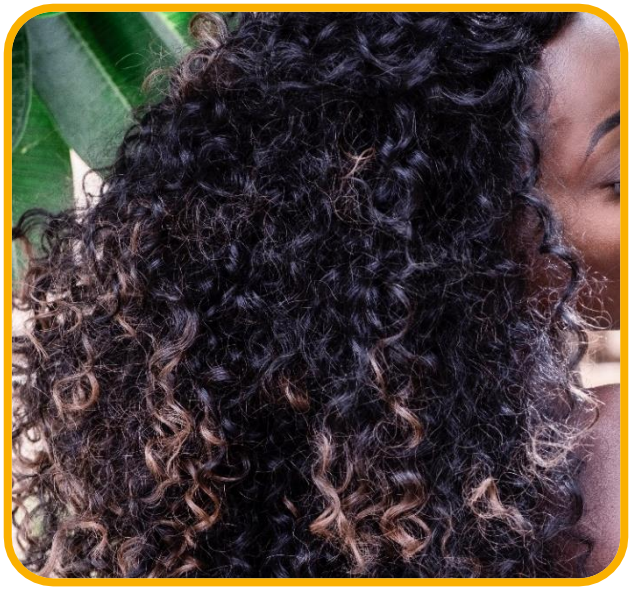

What do you think the job of each of these body parts is?

This is hair.

What is the job of your hair?

twinkl.com

Humans

Each part of your body has its own special job to do.

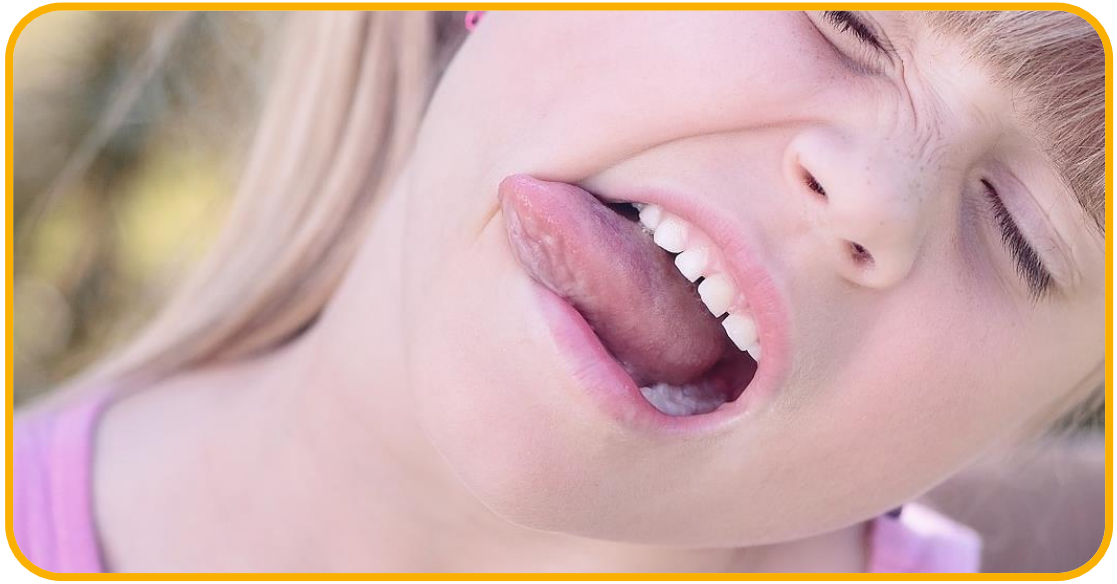

What do you think the job of each of these body parts is?

This is a mouth.

What is the job of your mouth?

twinkl.com

The Human Body

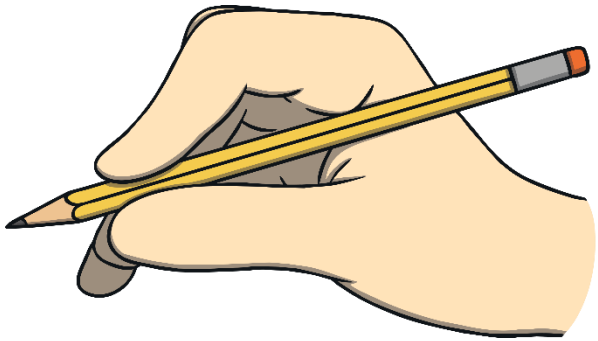

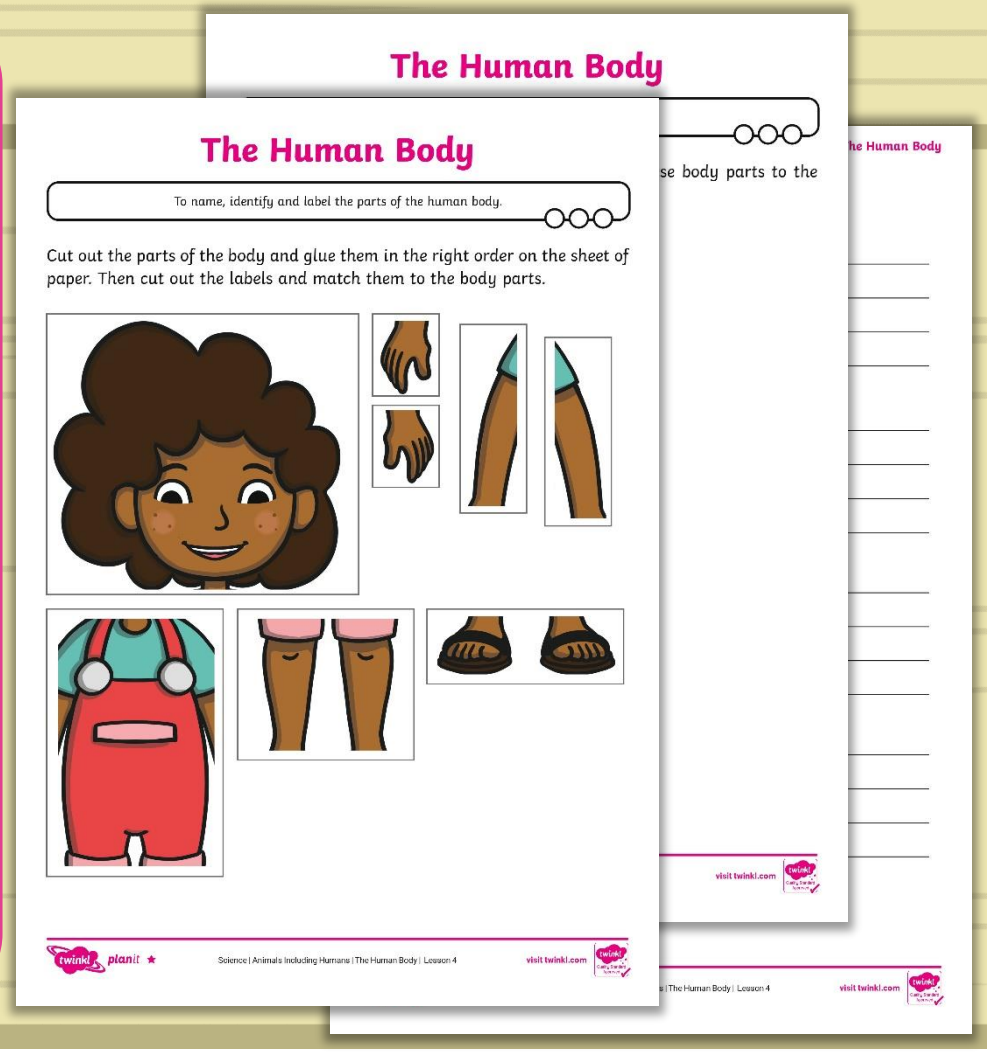

Complete the diagram of the human body by adding the missing body parts in the correct place. When the body is complete, add the labels to your diagram.

twinkl.com

Body Bingo

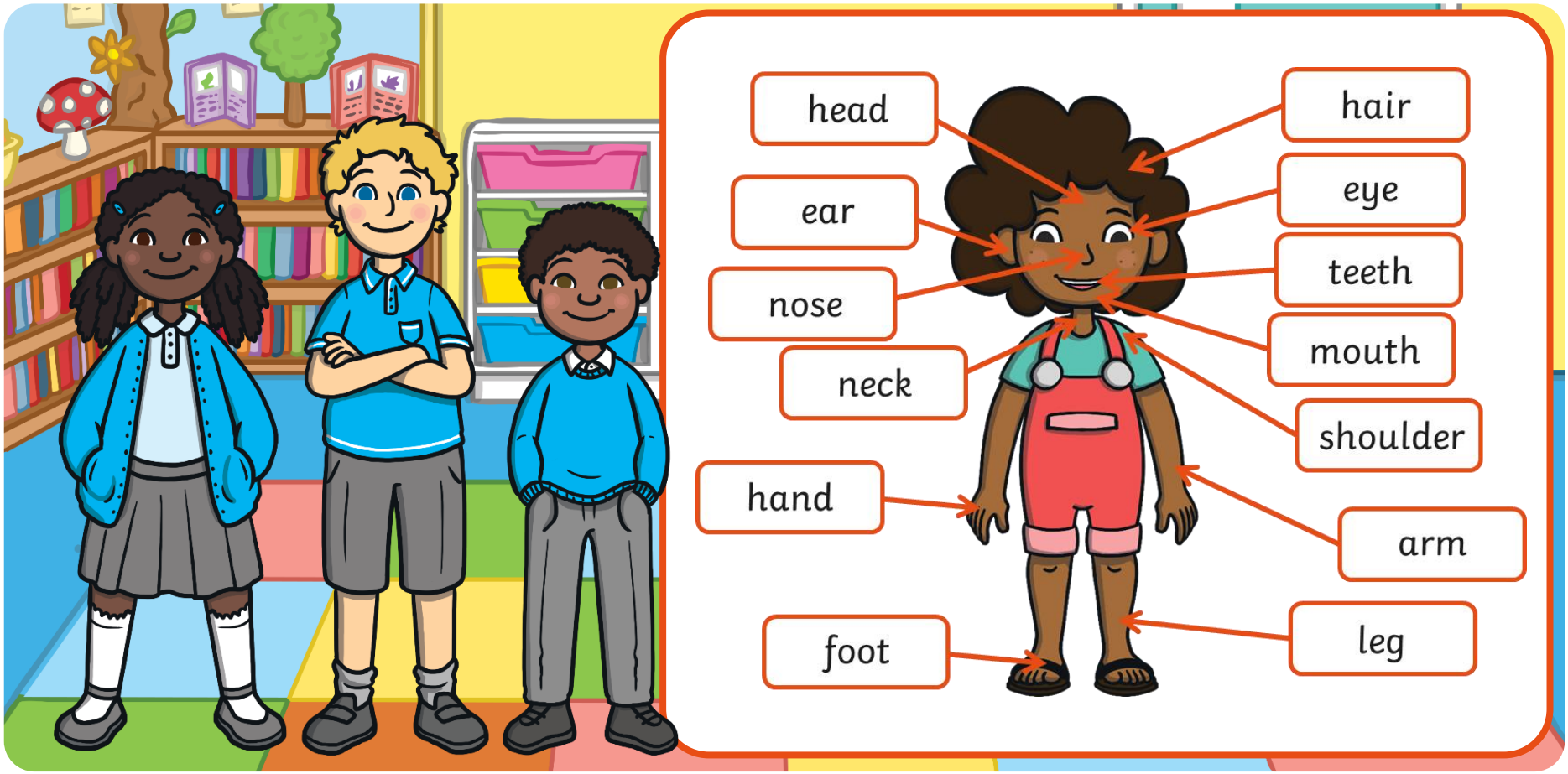

Whole Class

We are now going to play Body Bingo.

twinkl.com

Aim

- To name, identify and label the parts of the human body.

Success Criteria

- I can name parts of the human body.
- I can identify parts of the body.
- I can label a diagram to show parts of the body.

twinkl.com

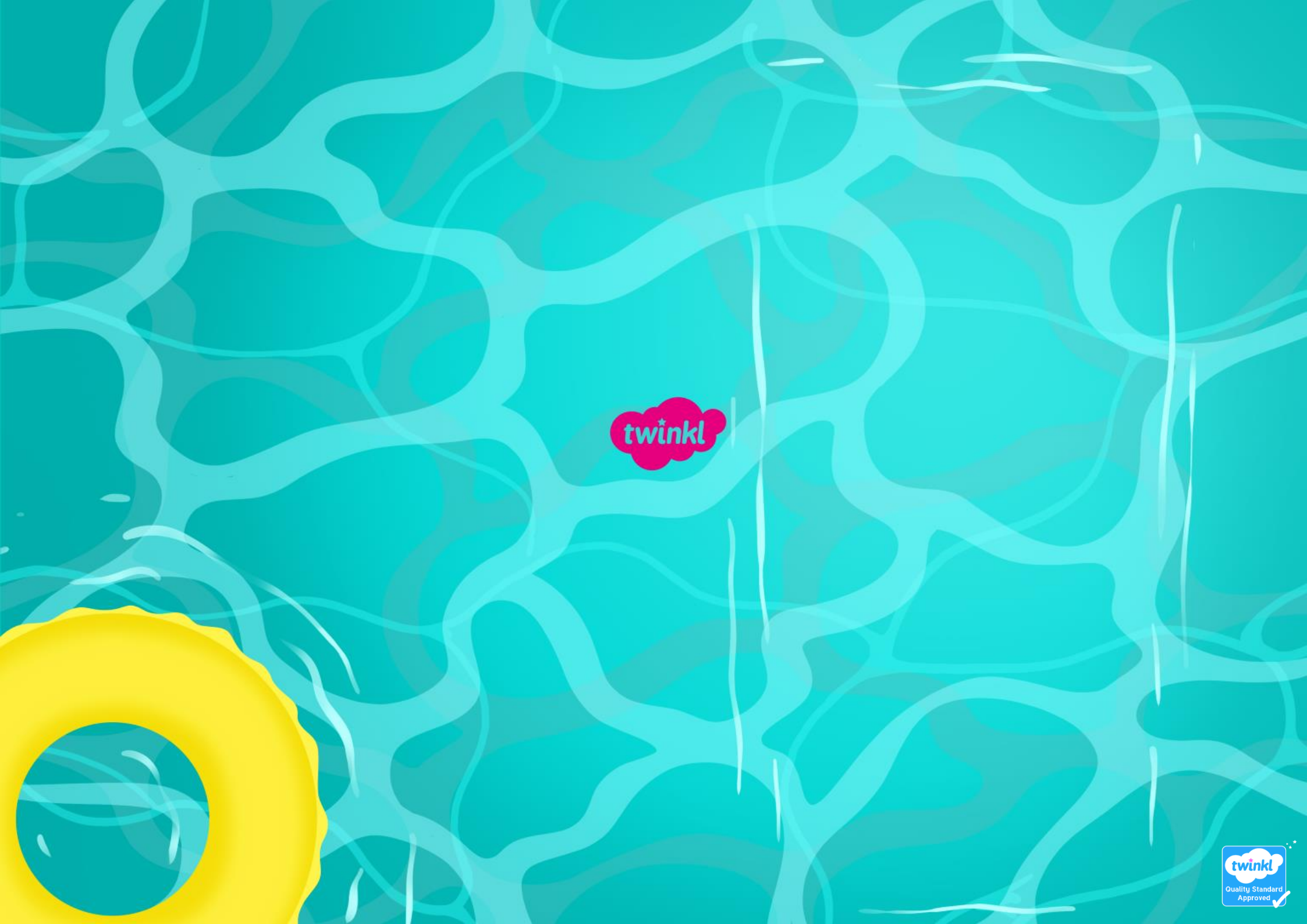
twinkl
twinkl
Quality Standard
Approved