Half Past - Tick

I can use a clock to tell the time to half past the hour.

Which clock is showing the correct time? Tick if the time is correct. Put a cross in the box if the clock time is wrong.

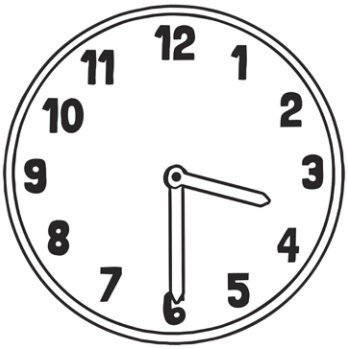

half past 3 ☑

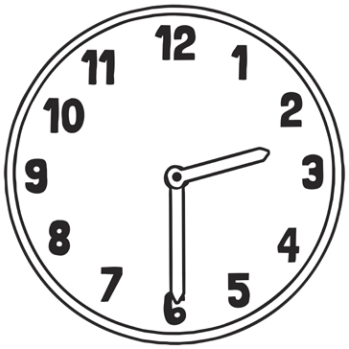

half past 8 ☐

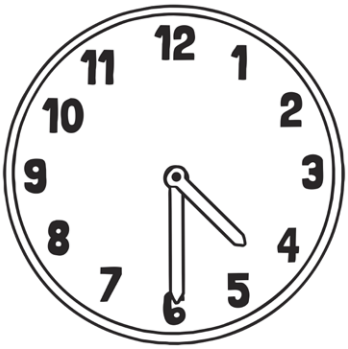

half past 6 ☐

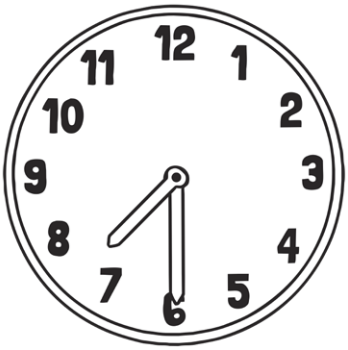

half past 7 ☐

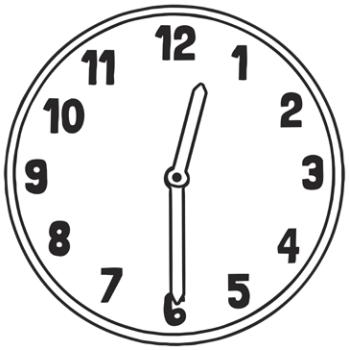

half past 12 ☐

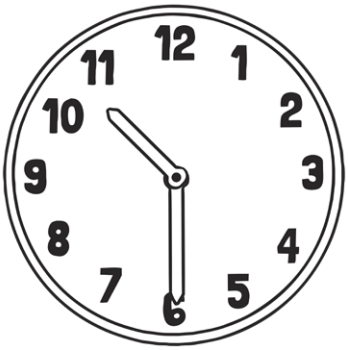

half past 10 ☐

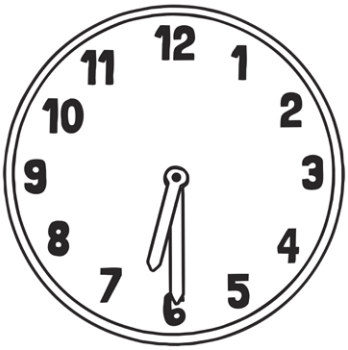

half past 5 ☐

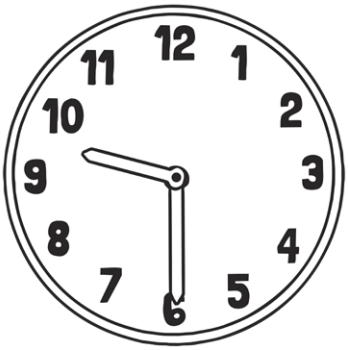

half past 11 ☐

Half Past - Tick **Answers**

I can use a clock to tell the time to half past the hour.

Which clock is showing the correct time? Tick if the time is correct. Put a cross in the box if the clock time is wrong.

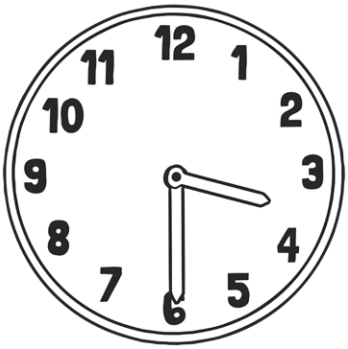

half past 3 ✓

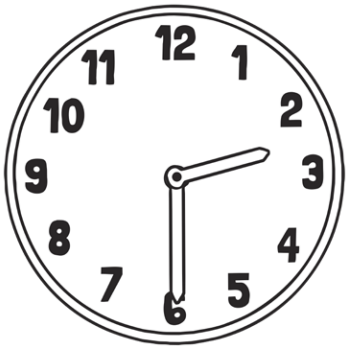

half past 8 X

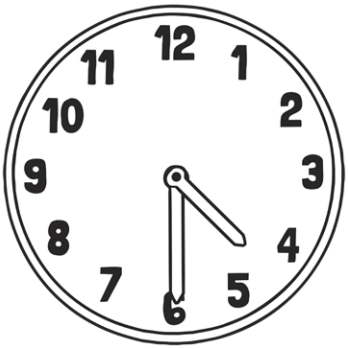

half past 6 X

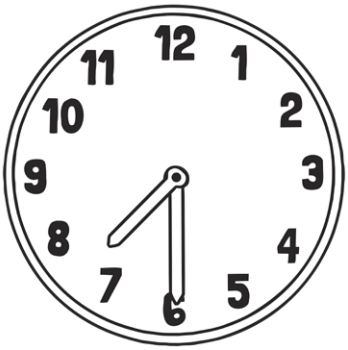

half past 7 ✓

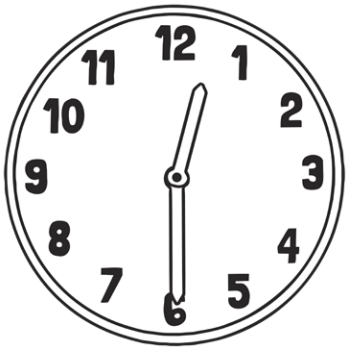

half past 12 ✓

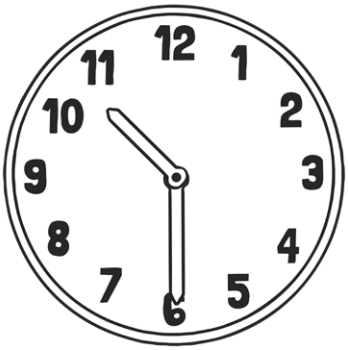

half past 10 ✓

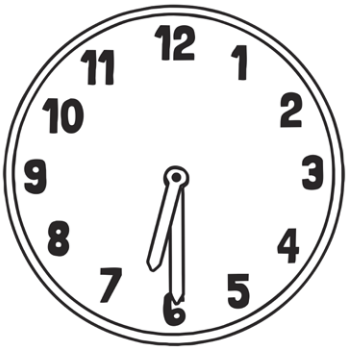

half past 5 X

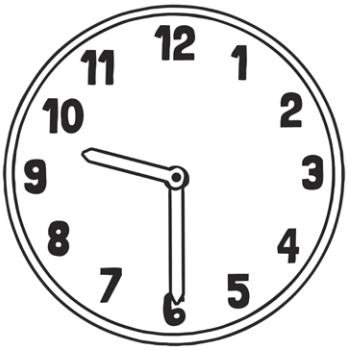

half past 11 X