Term 3 Week 6

- Recognise different angles
- Carry out the four operations to solve simple word problems.
- Read and interpret data on bar charts.
- Read and interpret data on pictograms.

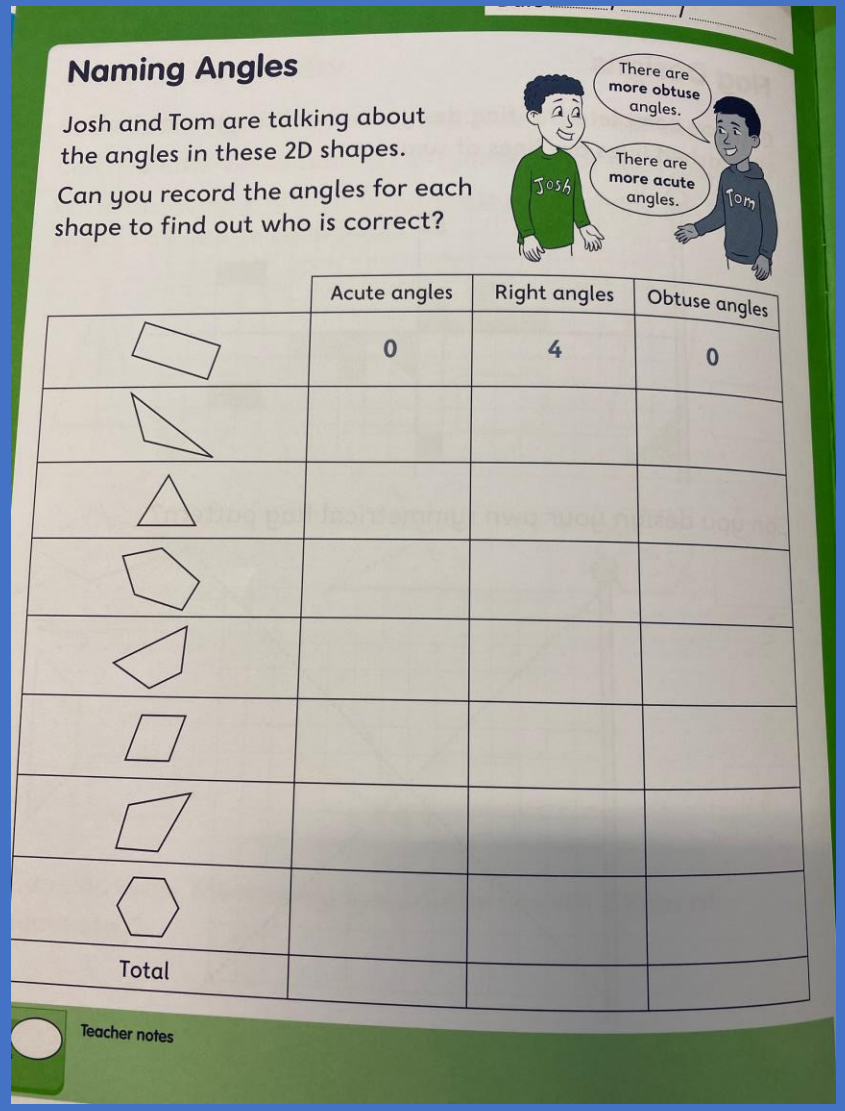

Naming Angles

Josh and Tom are talking about the angles in these 2D shapes.

Can you record the angles for each shape to find out who is correct?

	Acute angles	Right angles	Obtuse angles
	0	4	0
Total			

Teacher notes

Angles recap

Acute angles are less than 90˚

Right angles are exactly 90˚

Obtuse angles are more than 90˚

Statistics

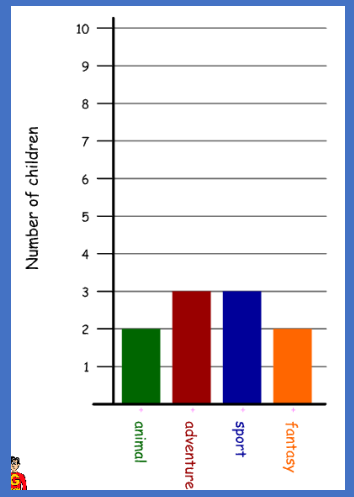

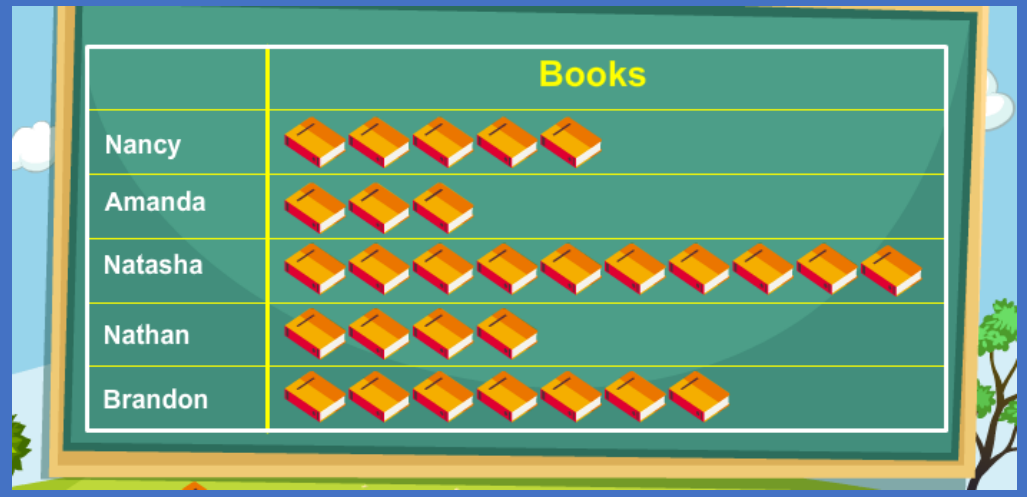

There are different types of charts and tables we can use to record information including bar charts and pictograms.

Bar Charts

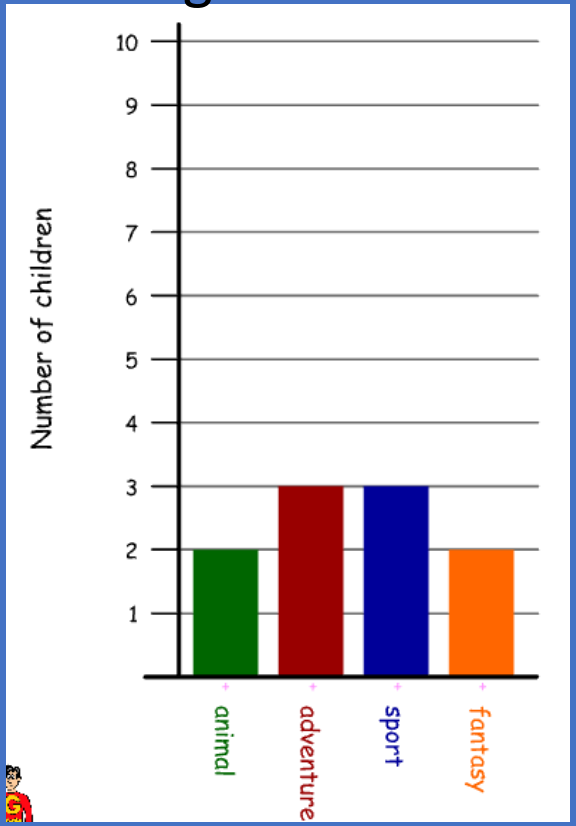

Y axis goes from the bottom up

Bar charts can be horizontal or vertical bars and they have information on the axis.

The Y axis usually has the numbers and the X axis has the category.

X axis goes across the bottom

Statistics

The information on the charts and tables is called data.
The data could be fixed; like a timetable, or it may be collected; like a survey.

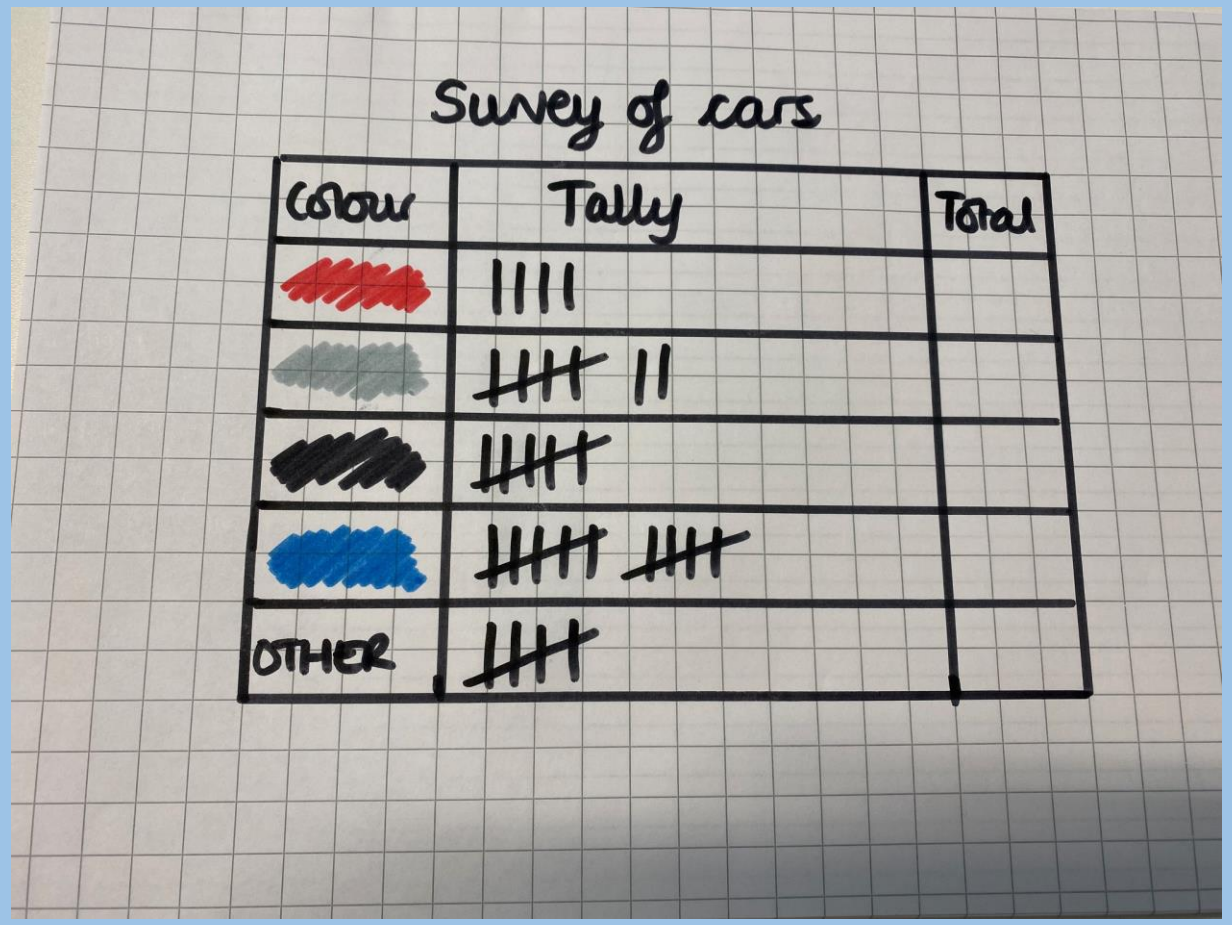

Can you complete a survey of the cars passing your house or in a local car park to collect some data?

Now you need to put the data into a chart.
Let’s start with a bar chart.

You will need to draw the x axis for the colour of cars and the y axis for the number.

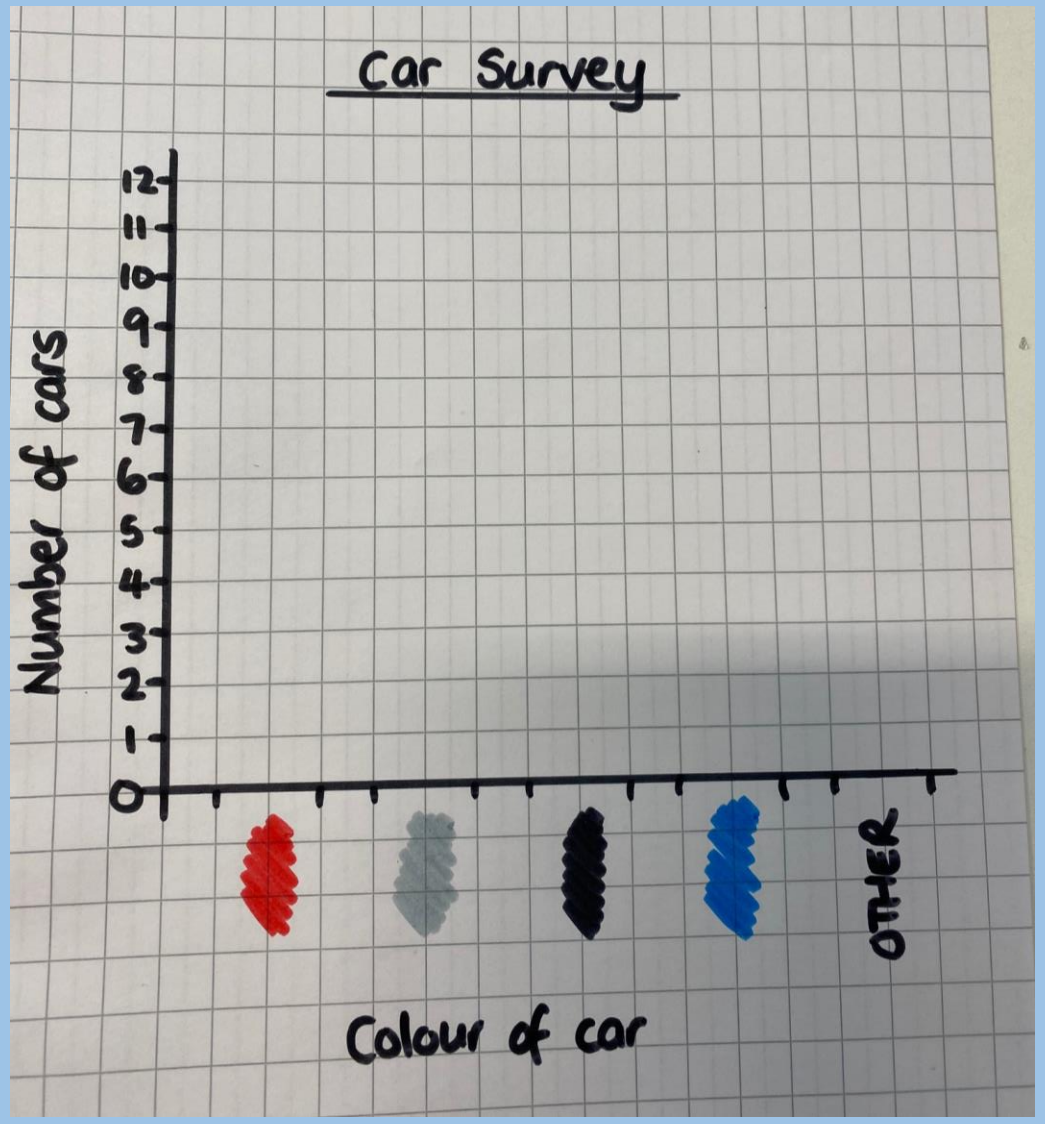

Next, you need to fill in the data you collected on your survey.

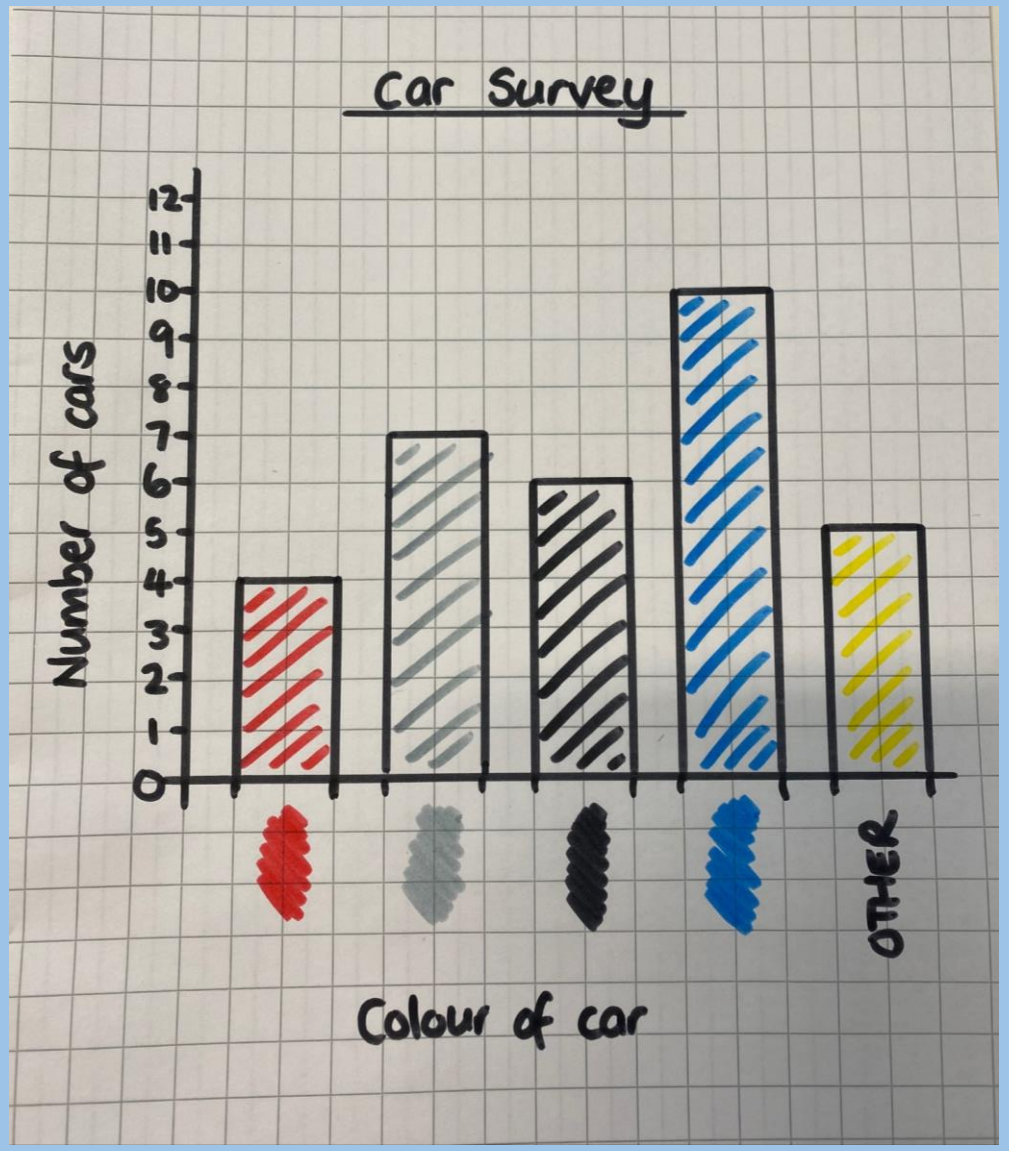

Statistics

As well as constructing the charts you also need to be able to read them and answer questions.

Have a go at this link to play the bar chart games.

Bar Charts Topmarks

What are you more confident in today?

Word problems ☺

Can you try three of the word problems from the selection given?
Check what operation you need to do (add, take away, multiply or divide) and write the calculation you are going to use.

There are 24 apples in the box. 6 have gone bad. How many are left to eat?

The calculation will be:
24 – 6 =

Statistics

Pictograms have pictures to represent a number.

Pictograms need to have a key so you know how much each picture is worth.

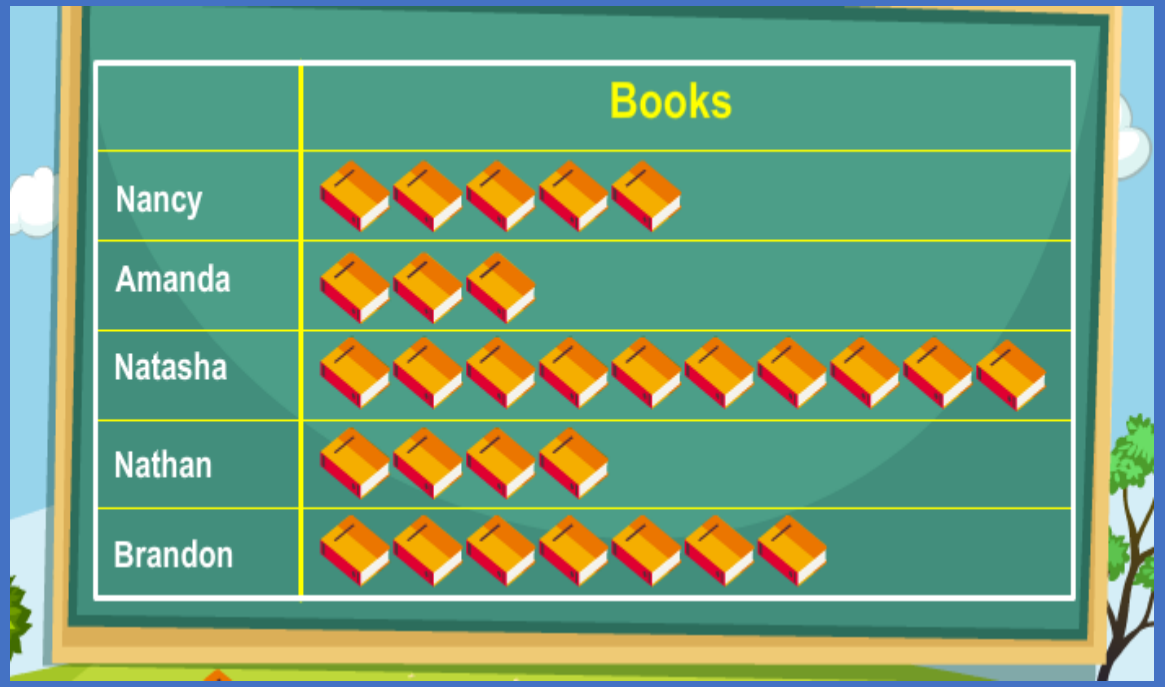

On this graph each book is worth 2.

Statistics

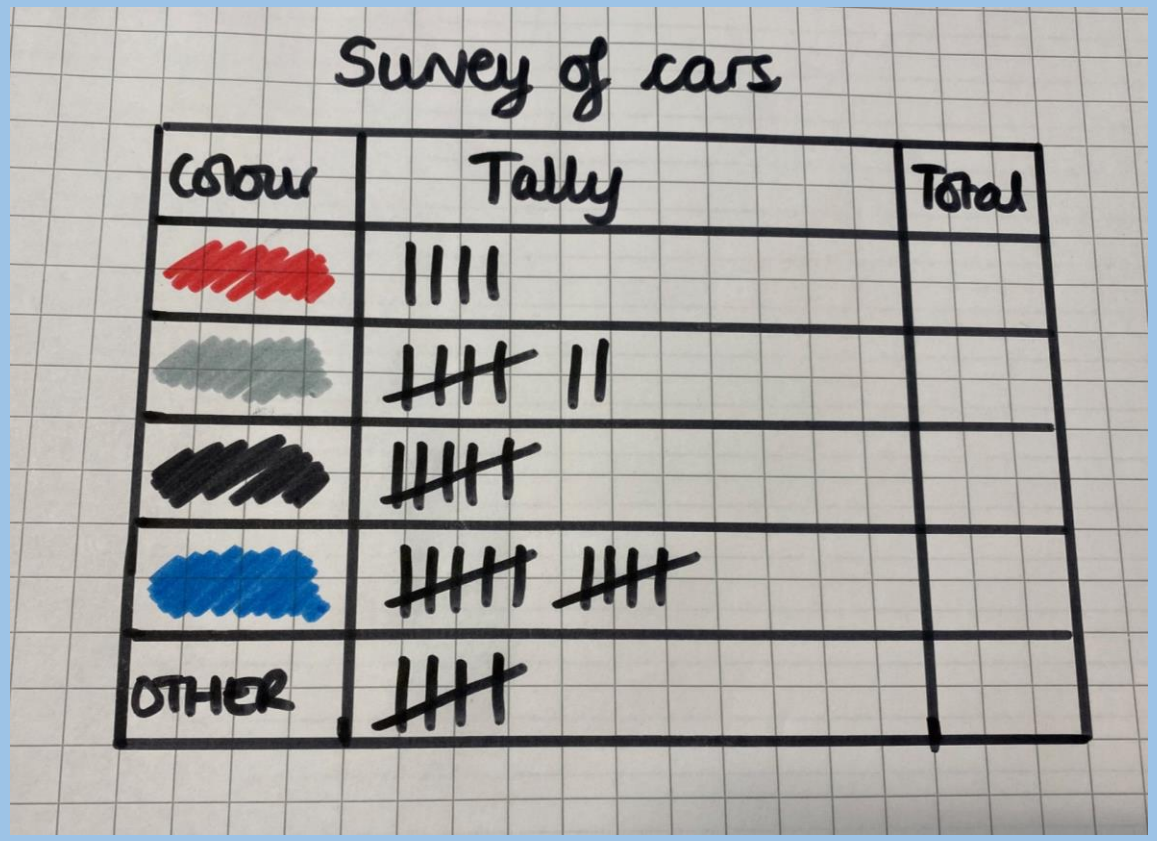

Using the same data you collected previously, you can make a pictogram.

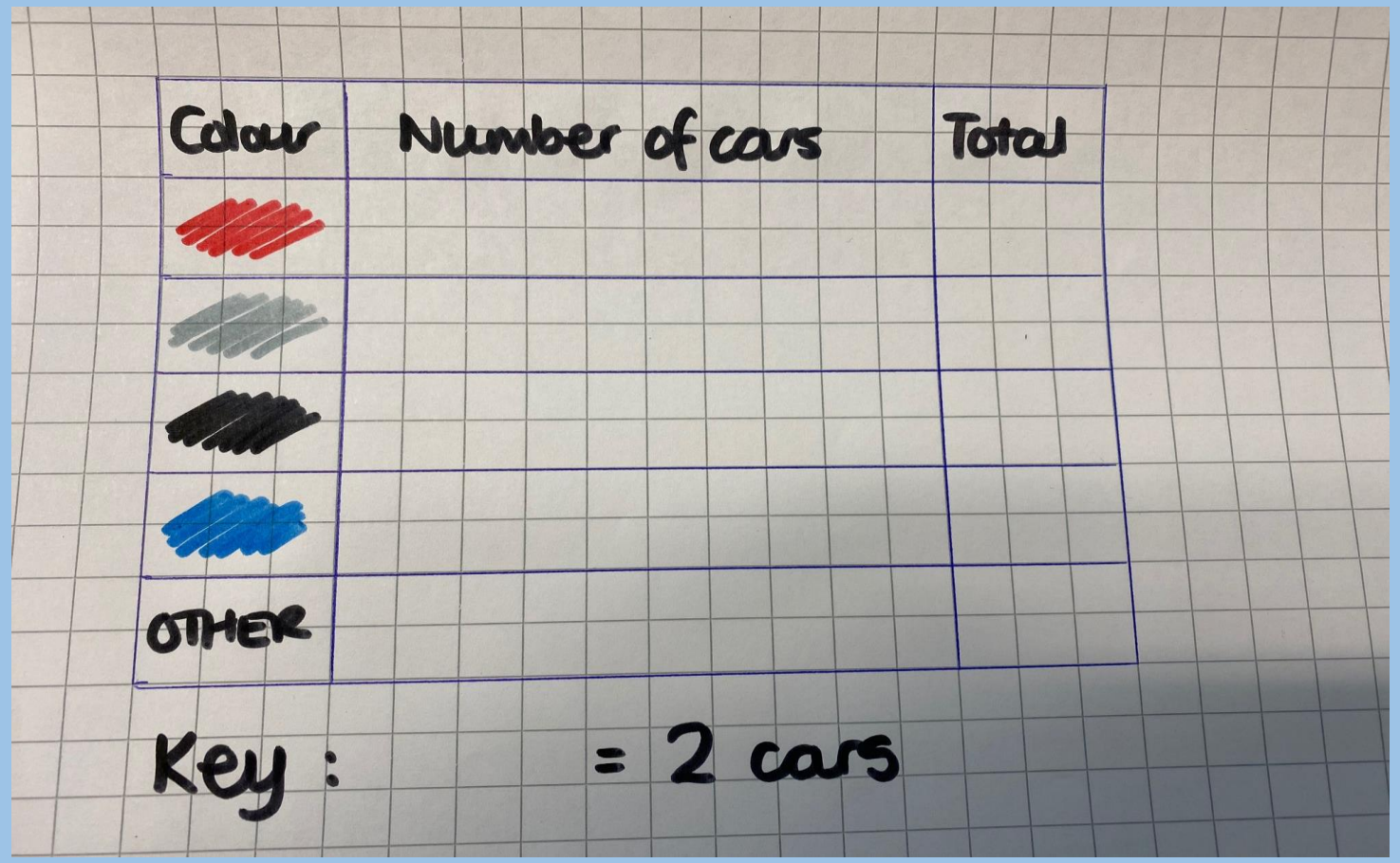

You need to draw the table using 3 columns;
Colour, Number of cars and Total

Next you need to put in the number using pictures. The key can either be for 1 or 2.

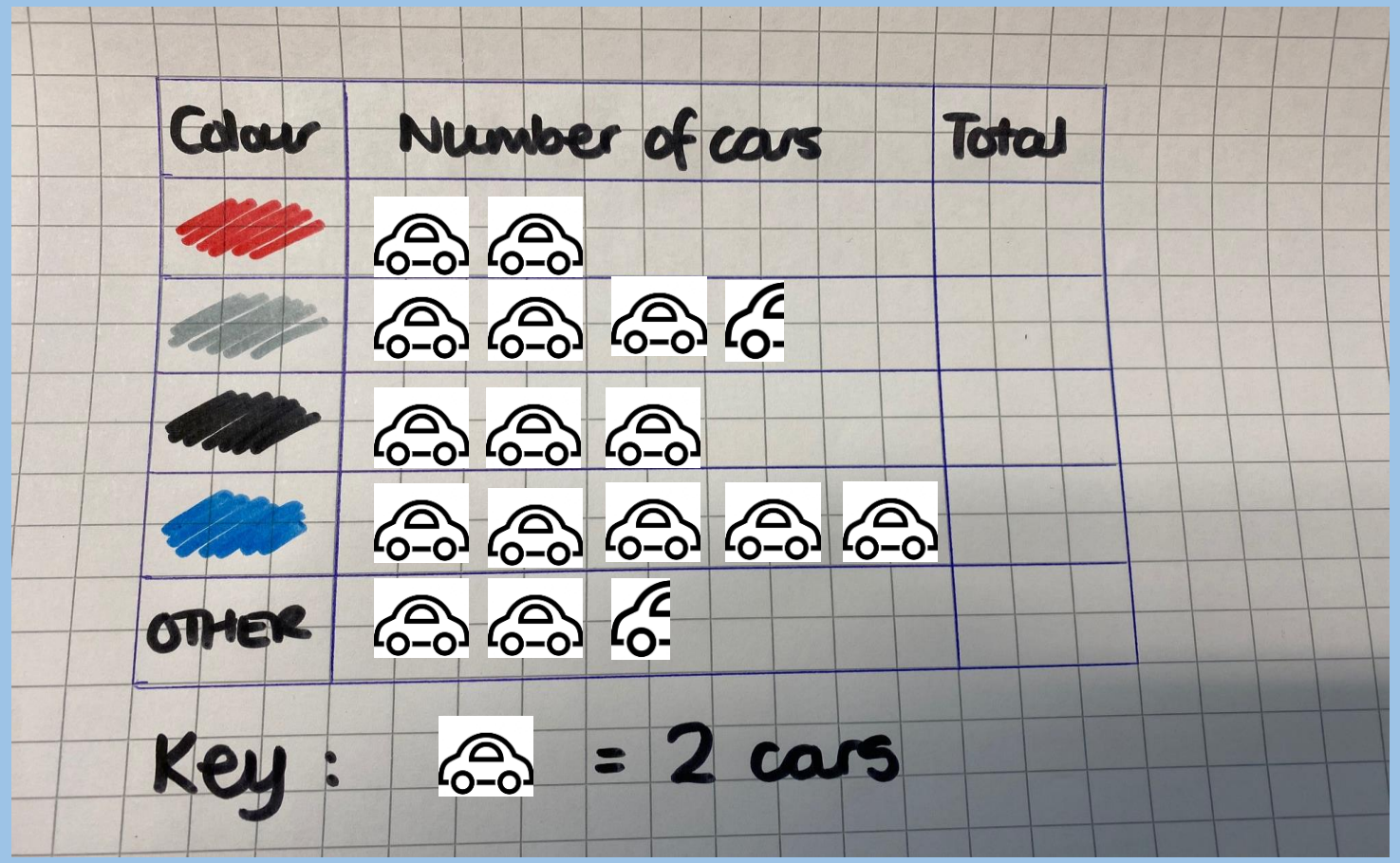

This one is for 2, so for 1 car I have to use half (½) a car.

On this pictogram the key is

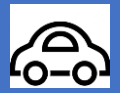 = 1 car

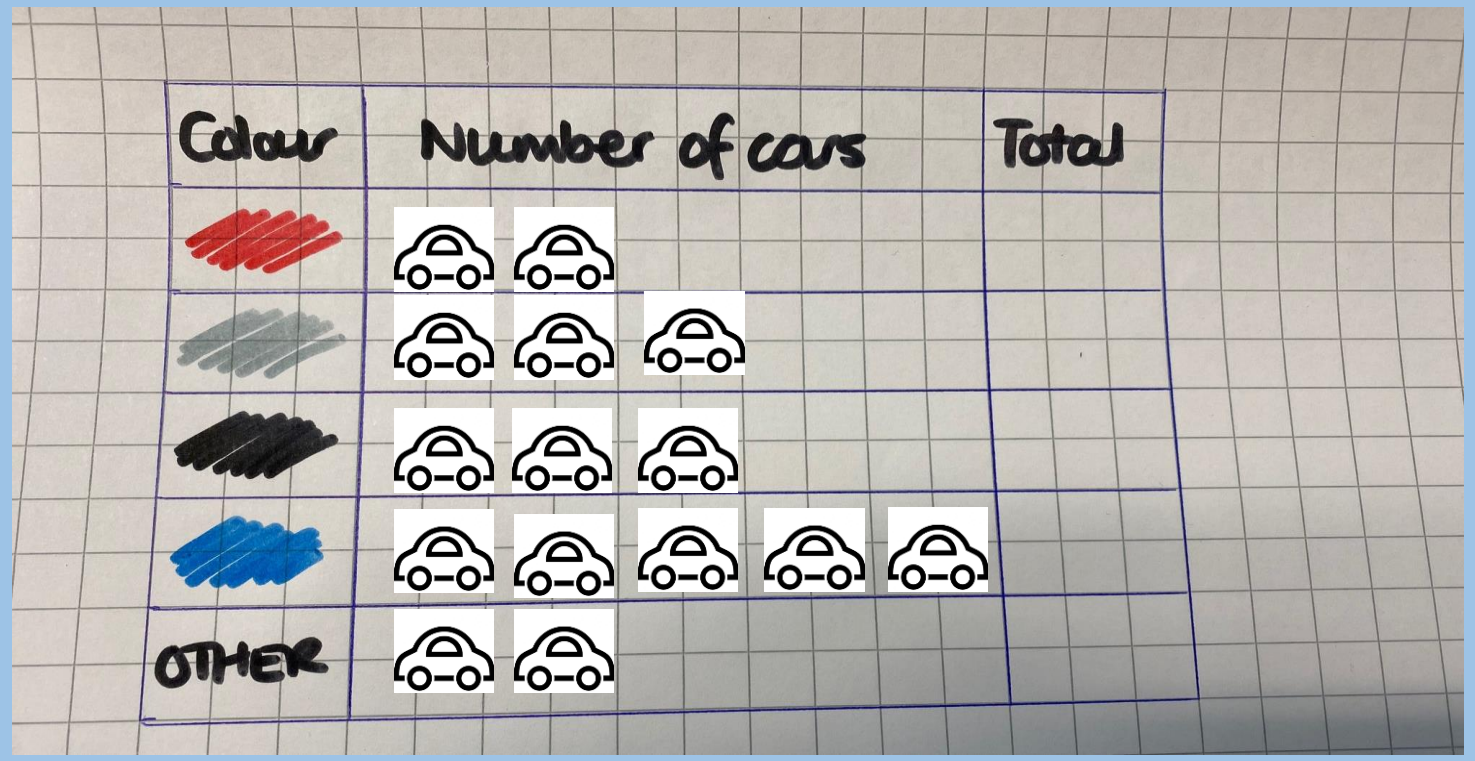

Can you fill in the totals?

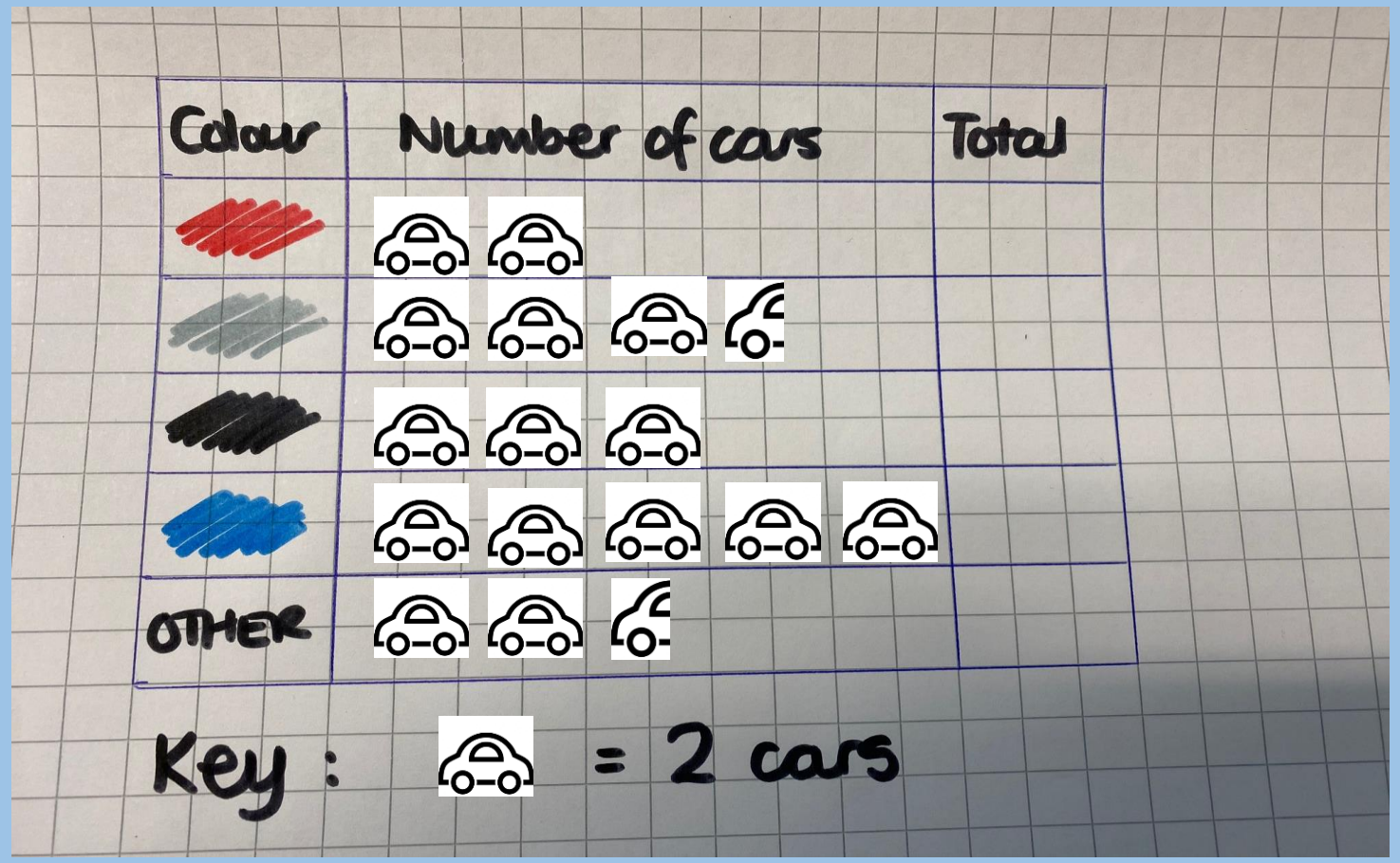

Statistics

Now you can try reading these pictograms.

Remember to check the key!

Pictograph Games (softschools.com)

What are you more confident in today?