Angles warm up

Can you see who has the right answer?

Naming Angles

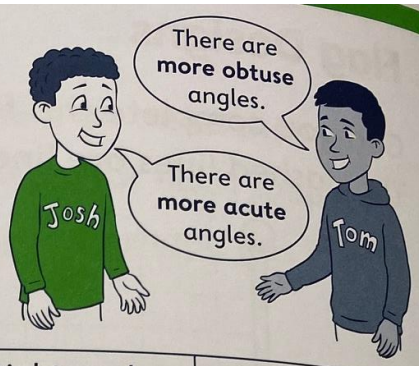

Josh and Tom are talking about the angles in these 2D shapes.

Can you record the angles for each shape to find out who is correct?

	Acute angles	Right angles	Obtuse angles
	0	4	0
Total			