Hungry Monster

Subtraction and Reasoning

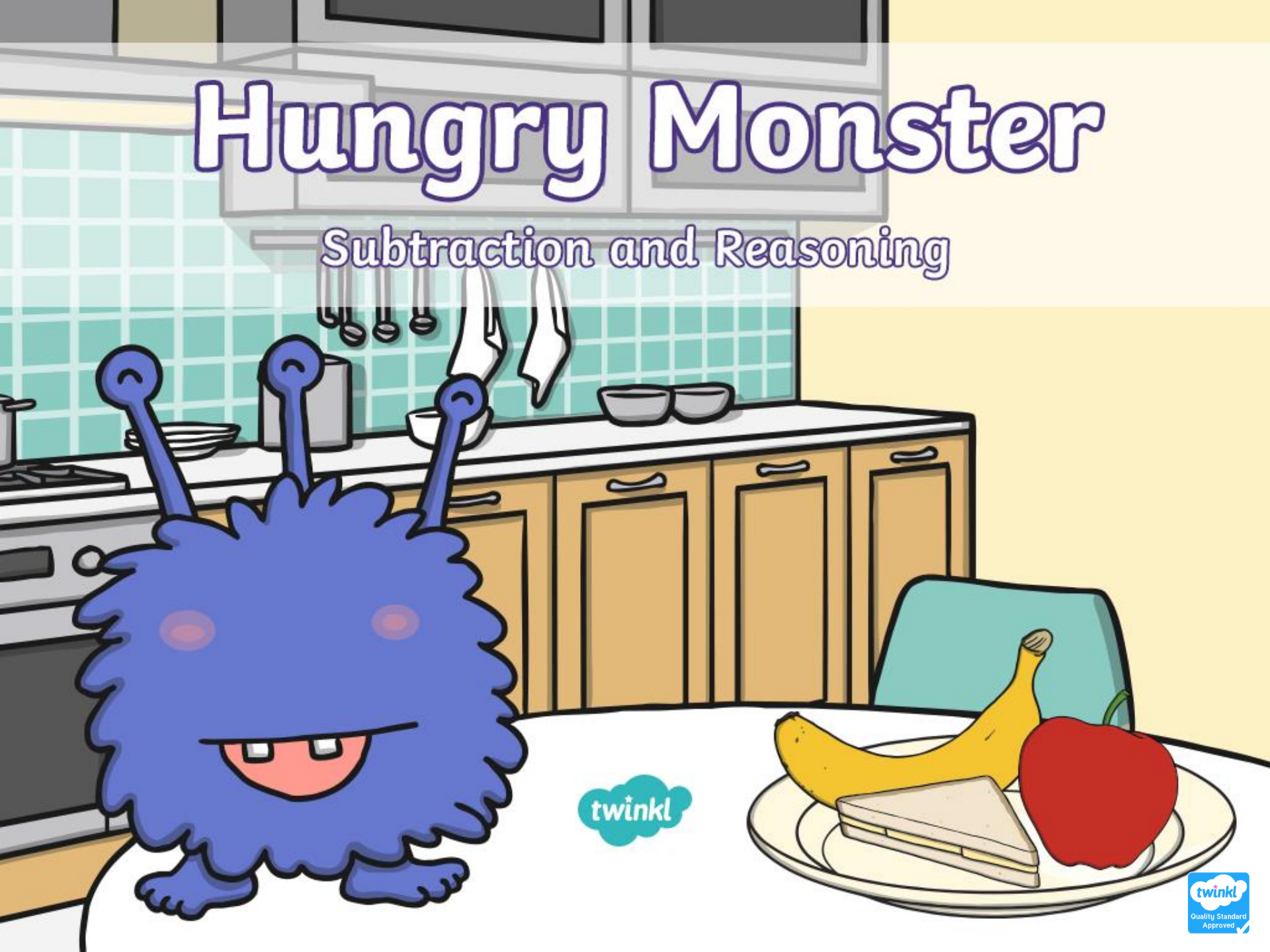

twinkl

twinkl Quality Standard Approved

Introduction

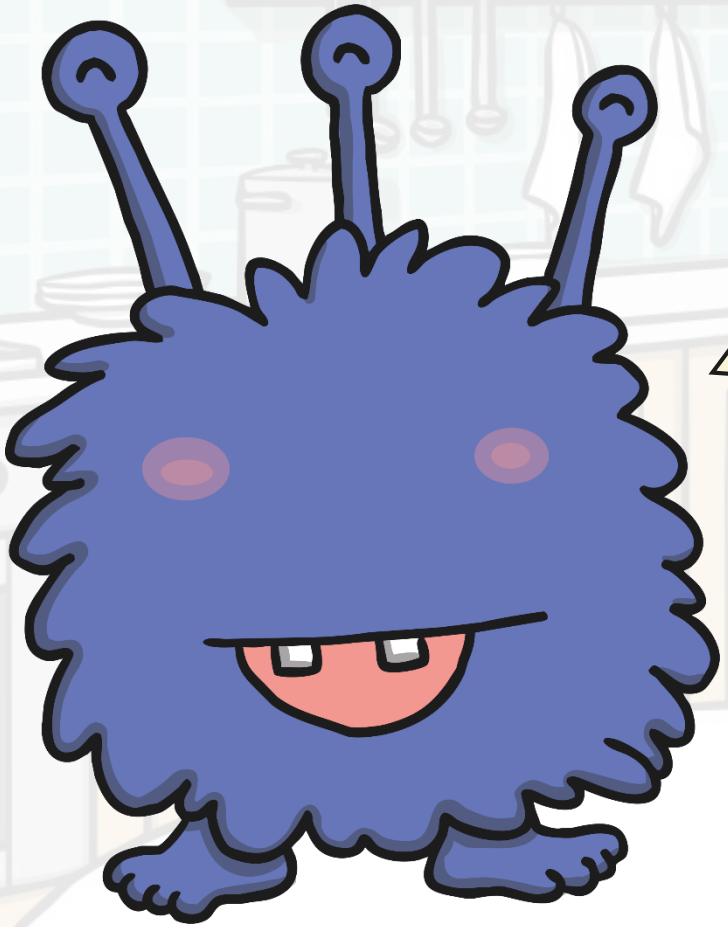

I am Hungry Monster!

I am always hungry and I love eating lots of food.

Can you help me work out how many things are left on each plate after I have eaten some?

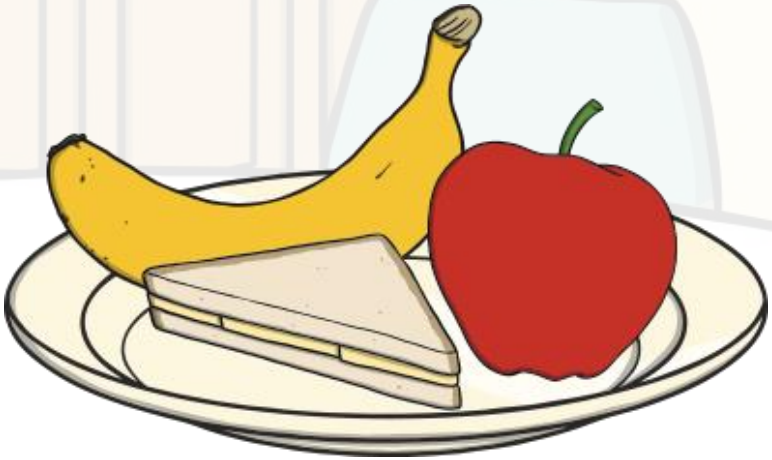

twinkl.com

How many buns are on the plate?

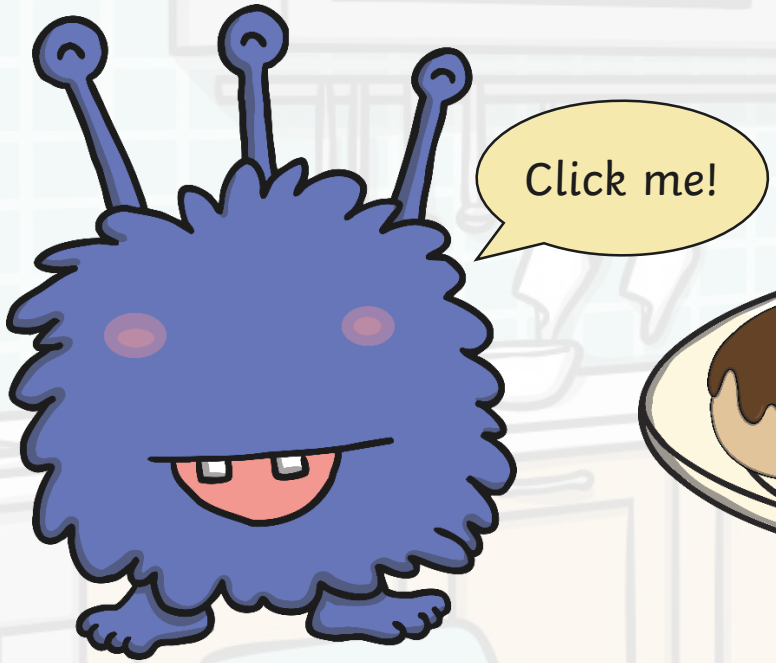

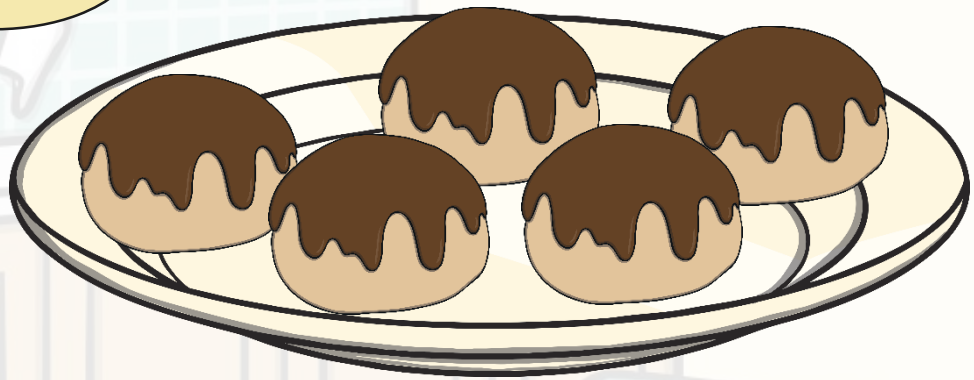

How many buns are left after Hungry Monster eats 1?
Can you explain this to a friend using the number line?

Answer

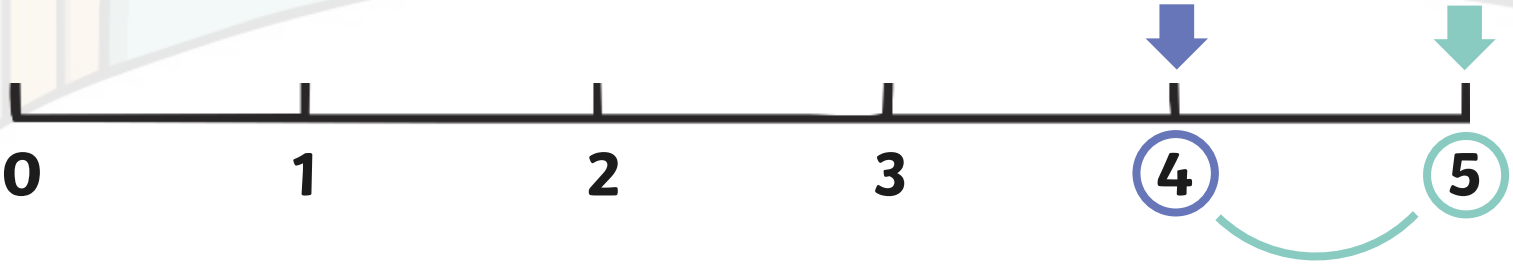

twinkl.com

How many apples are on the plate?

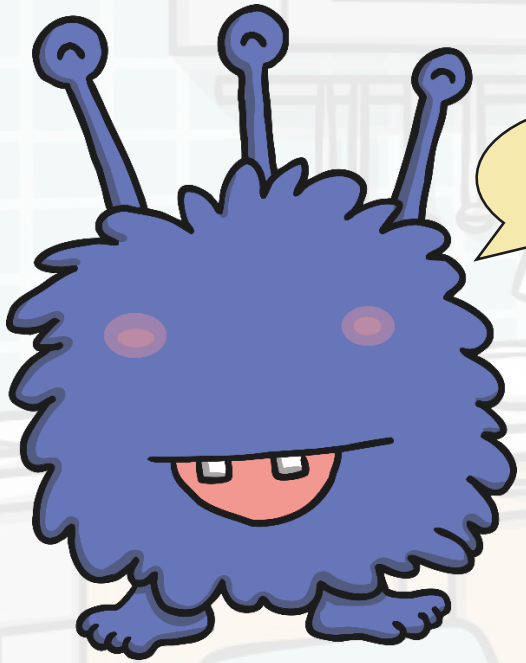

Click me!

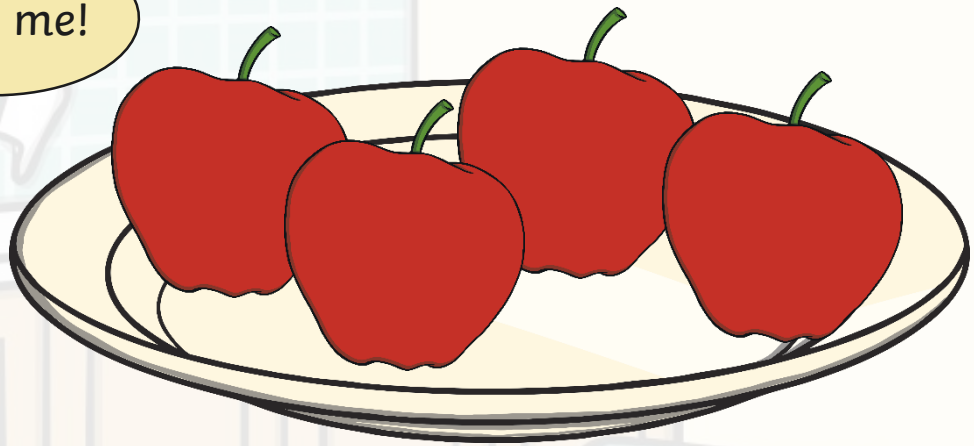

How many apples are left after Hungry Monster eats 1?
Can you check this on the number line?

Answer

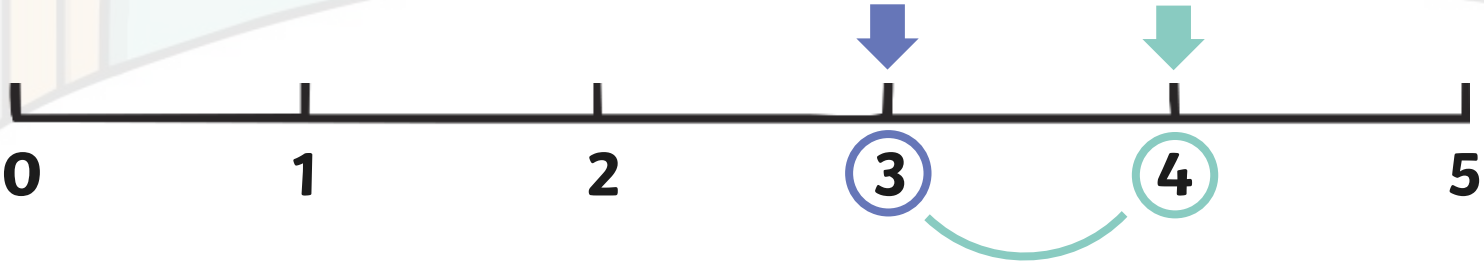

twinkl.com

How many bananas are on the plate?

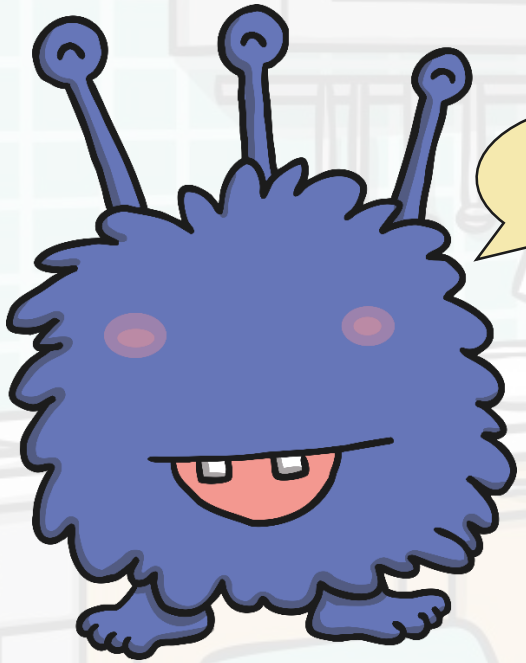

Click me!

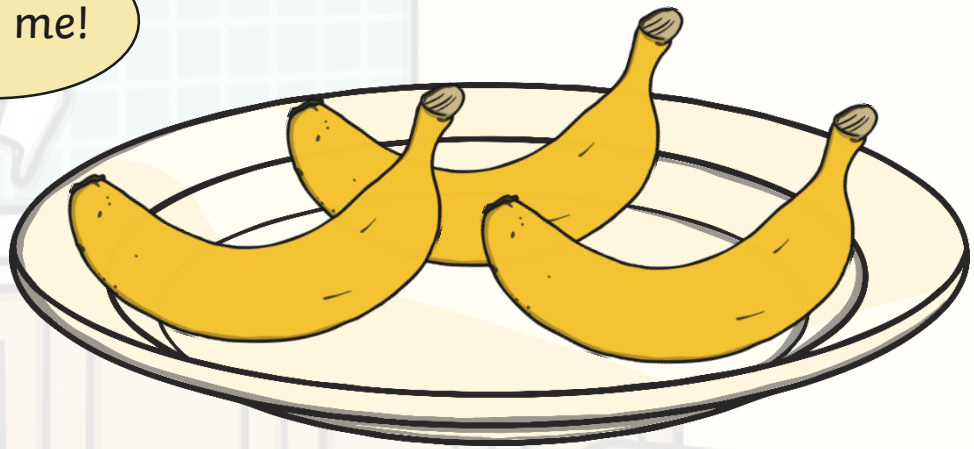

How many bananas are left after Hungry Monster eats 1? I think there will be 1 banana left. Am I correct? Why or why not?

Answer

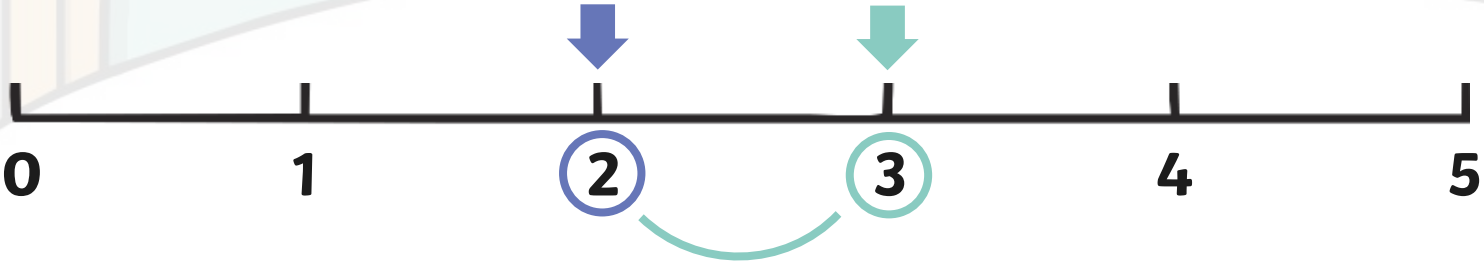

twinkl.com

How many sandwiches are on the plate?

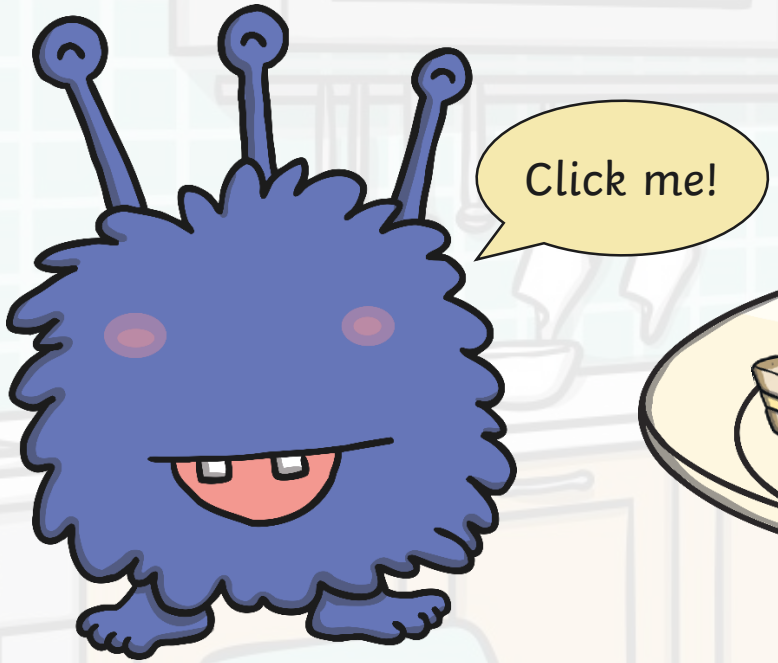

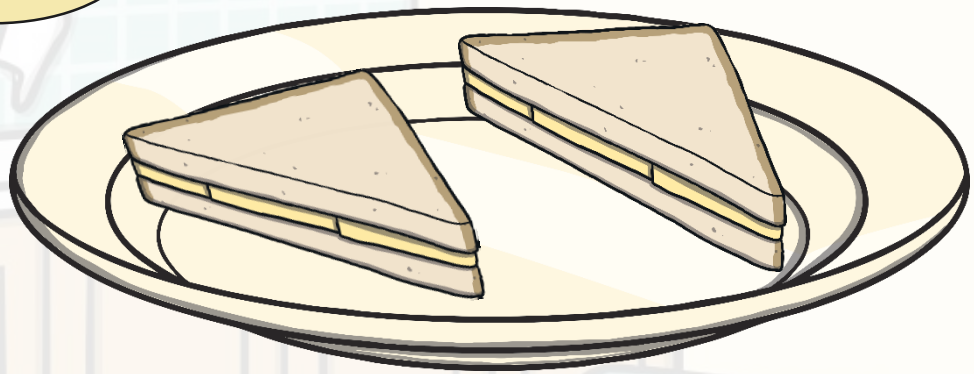

How many sandwiches are left after Hungry Monster eats 1?
What do you notice happening on the number line?

Answer

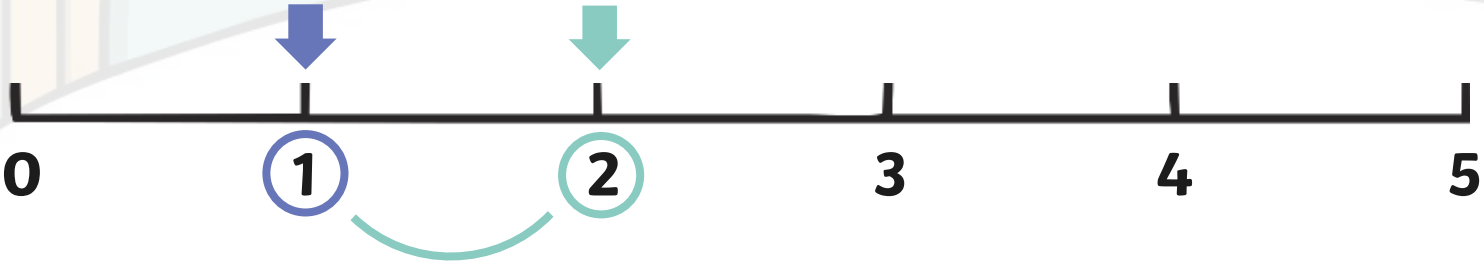

twinkl.com

How many strawberries are on the plate?

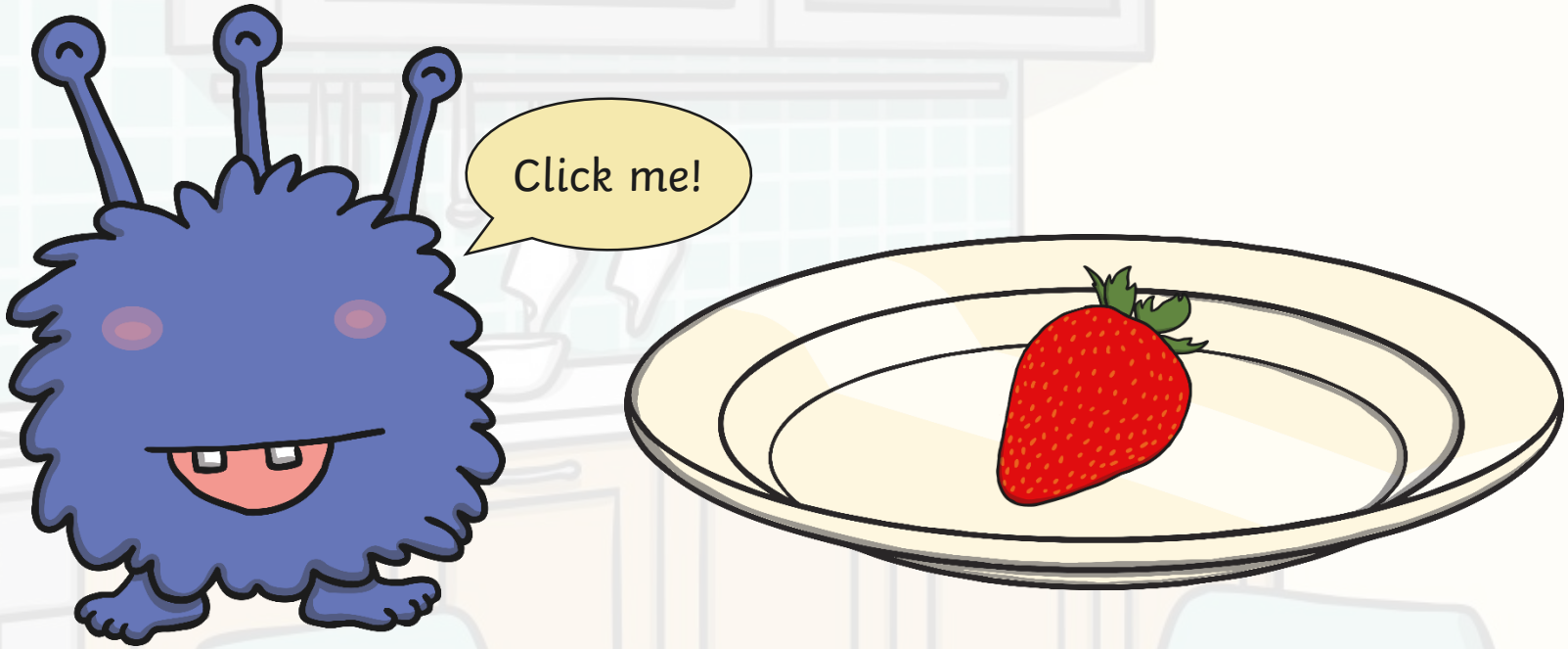

How many strawberries are left after Hungry Monster eats 1?
Can you show a friend how to do this using your fingers?

Answer

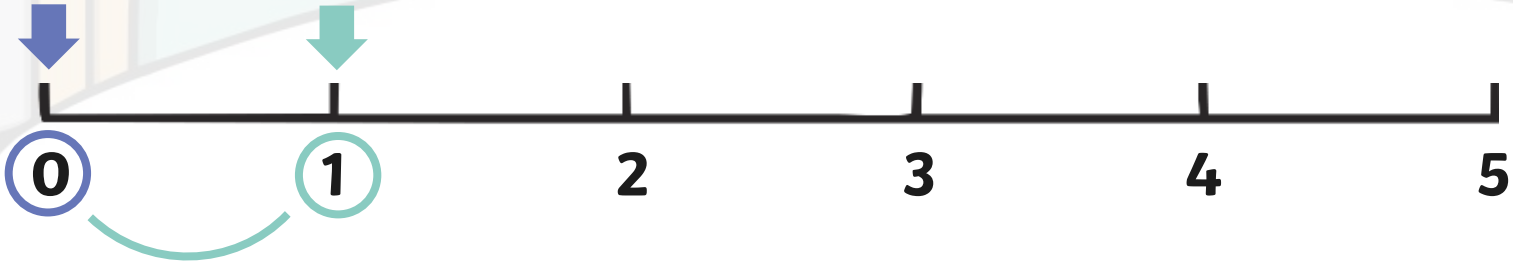

twinkl.com

How many pears are on the plate?

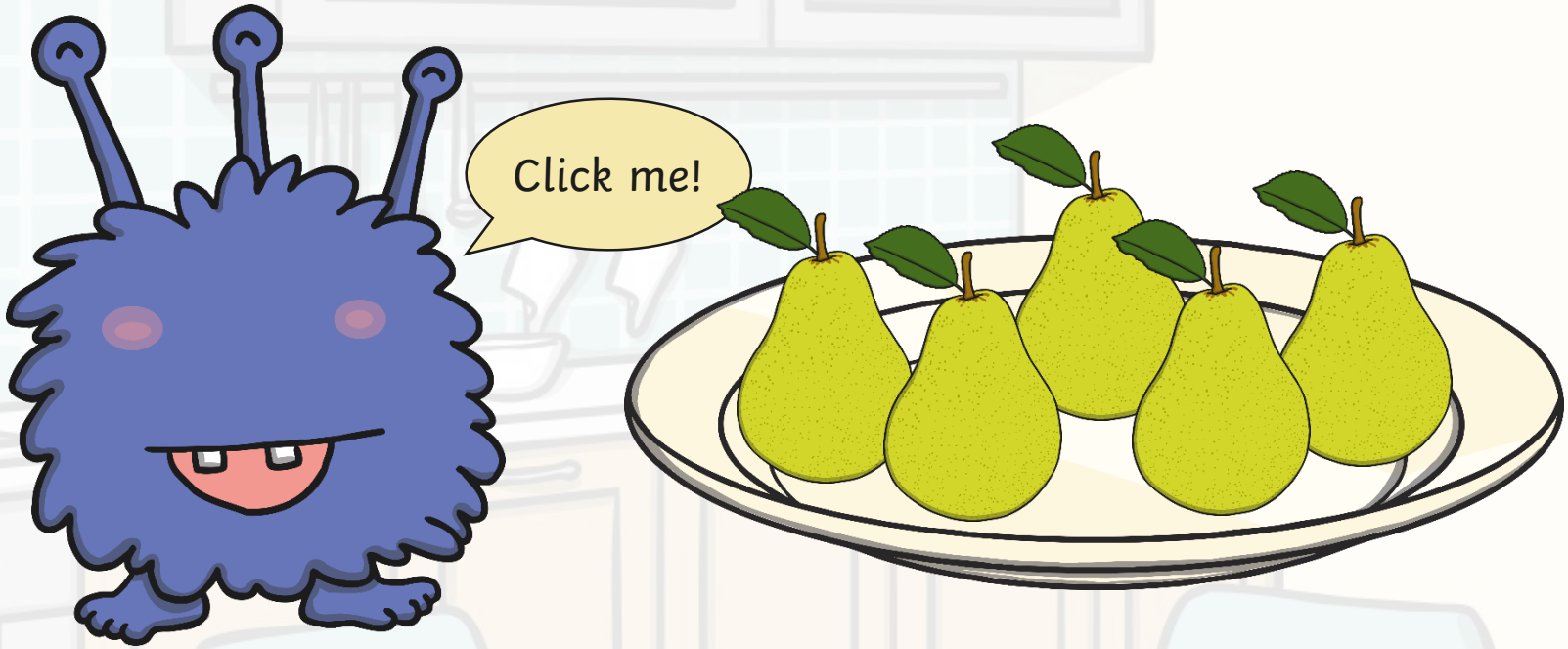

How many pears are left after Hungry Monster eats 2?
Can you tell a friend about what Hungry Monster did?

Answer

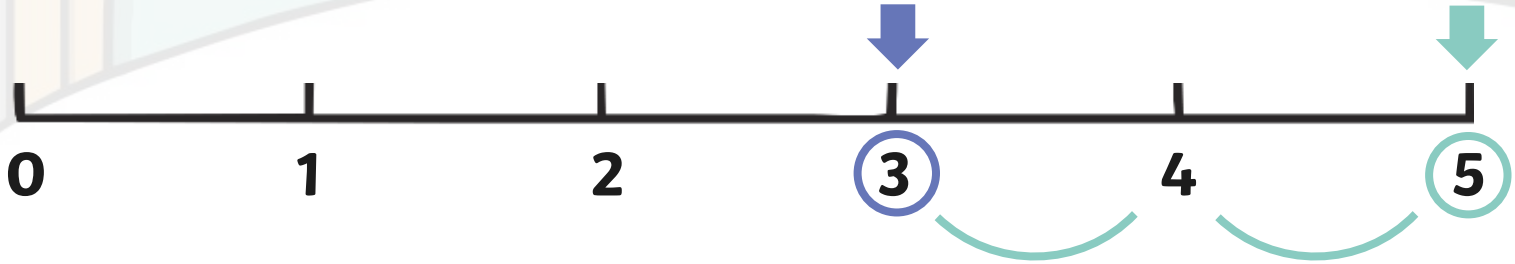

twinkl.com

How many cakes are on the plate?

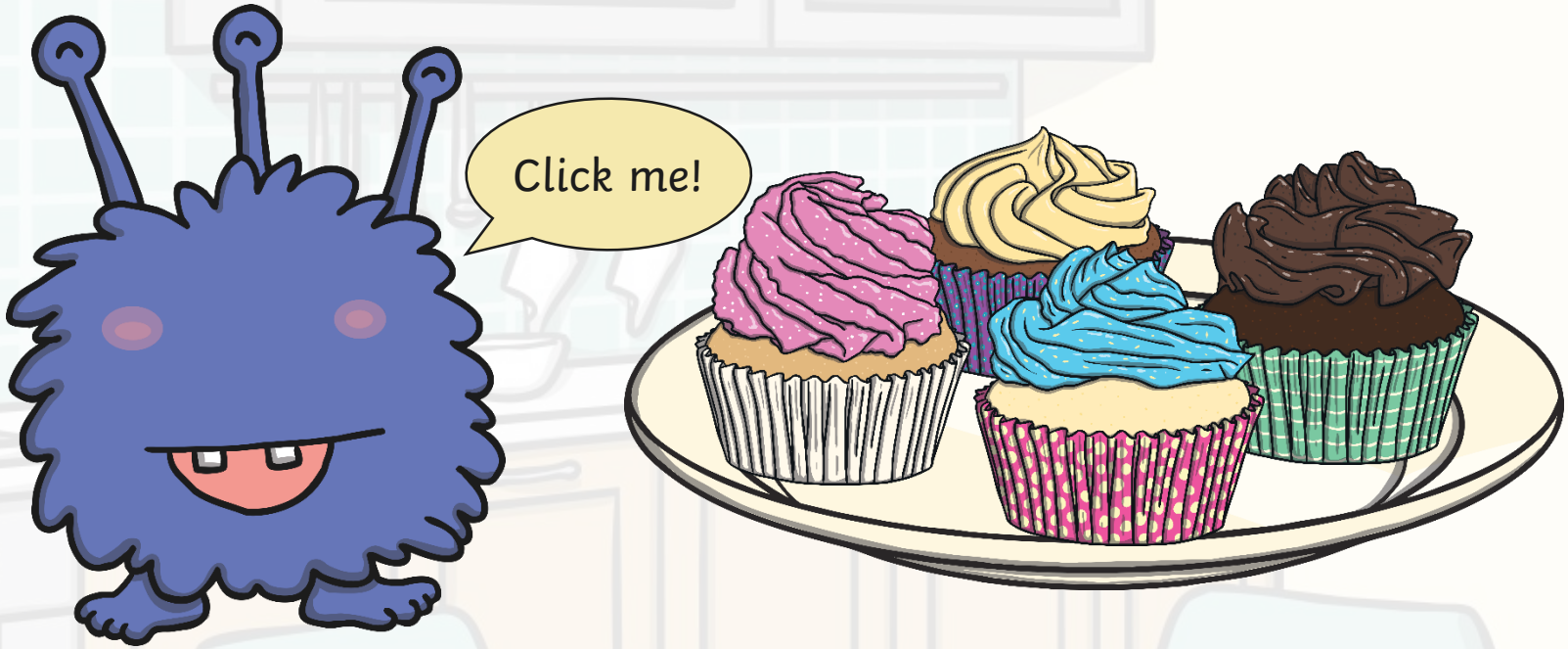

How many cakes are left after Hungry Monster eats 2? Can you say a sentence about the cakes using the words ‘take away’?

Answer

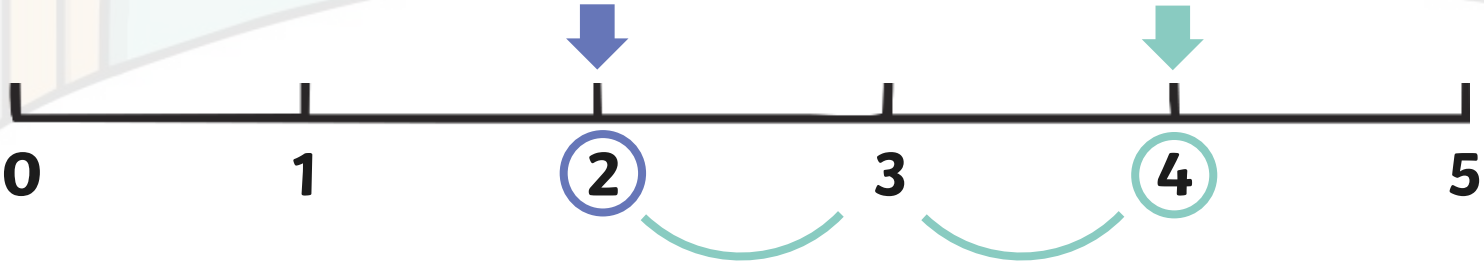

twinkl.com

How many pies are on the plate?

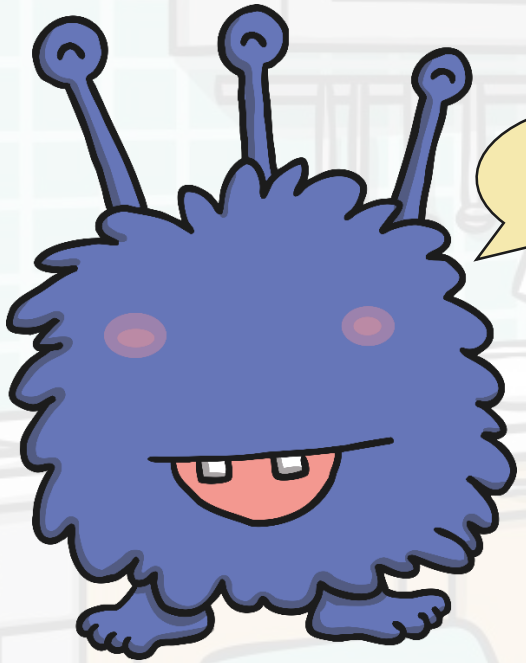

Click me!

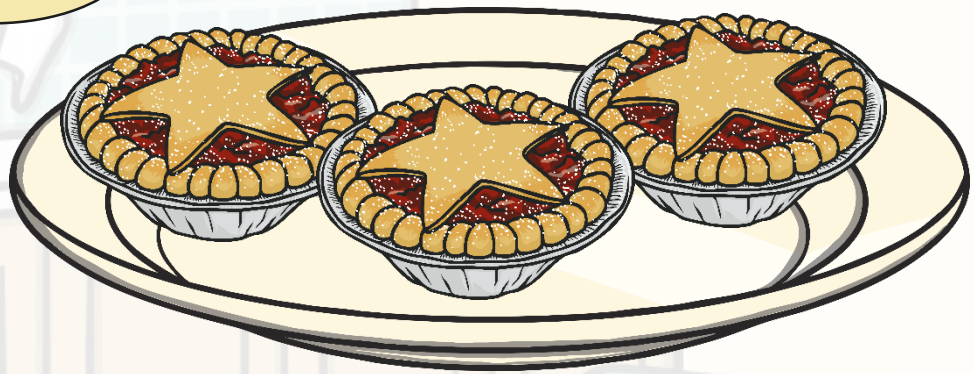

How many pies are left after Hungry Monster eats 3? When we take things away, what happens on a number line?

Answer

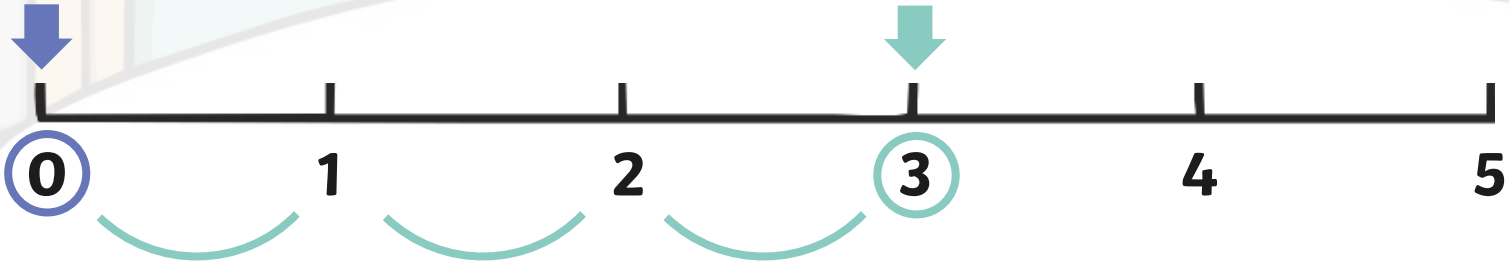

twinkl.com

The End

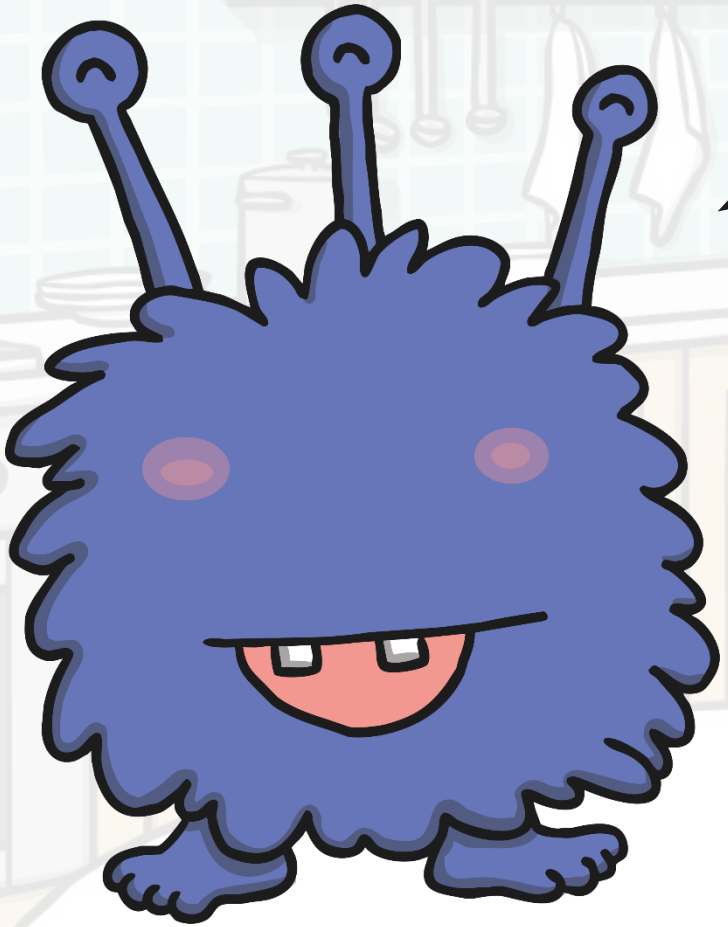

Thank you for helping me to work out how much food is left for me to eat tomorrow!

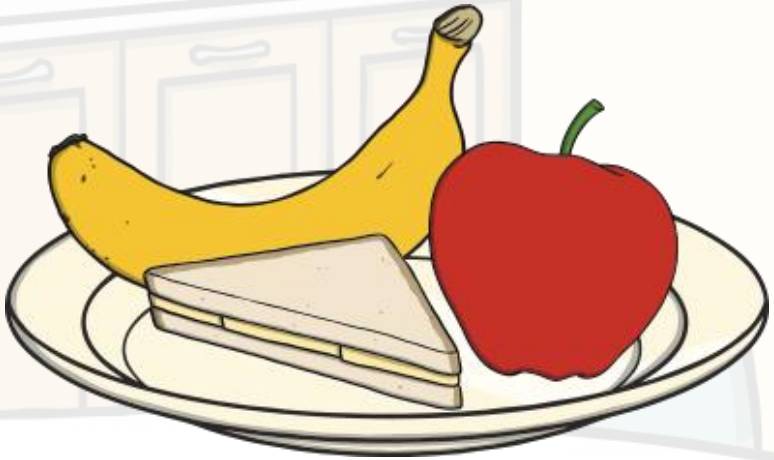

Click to play again.

twinkl.com

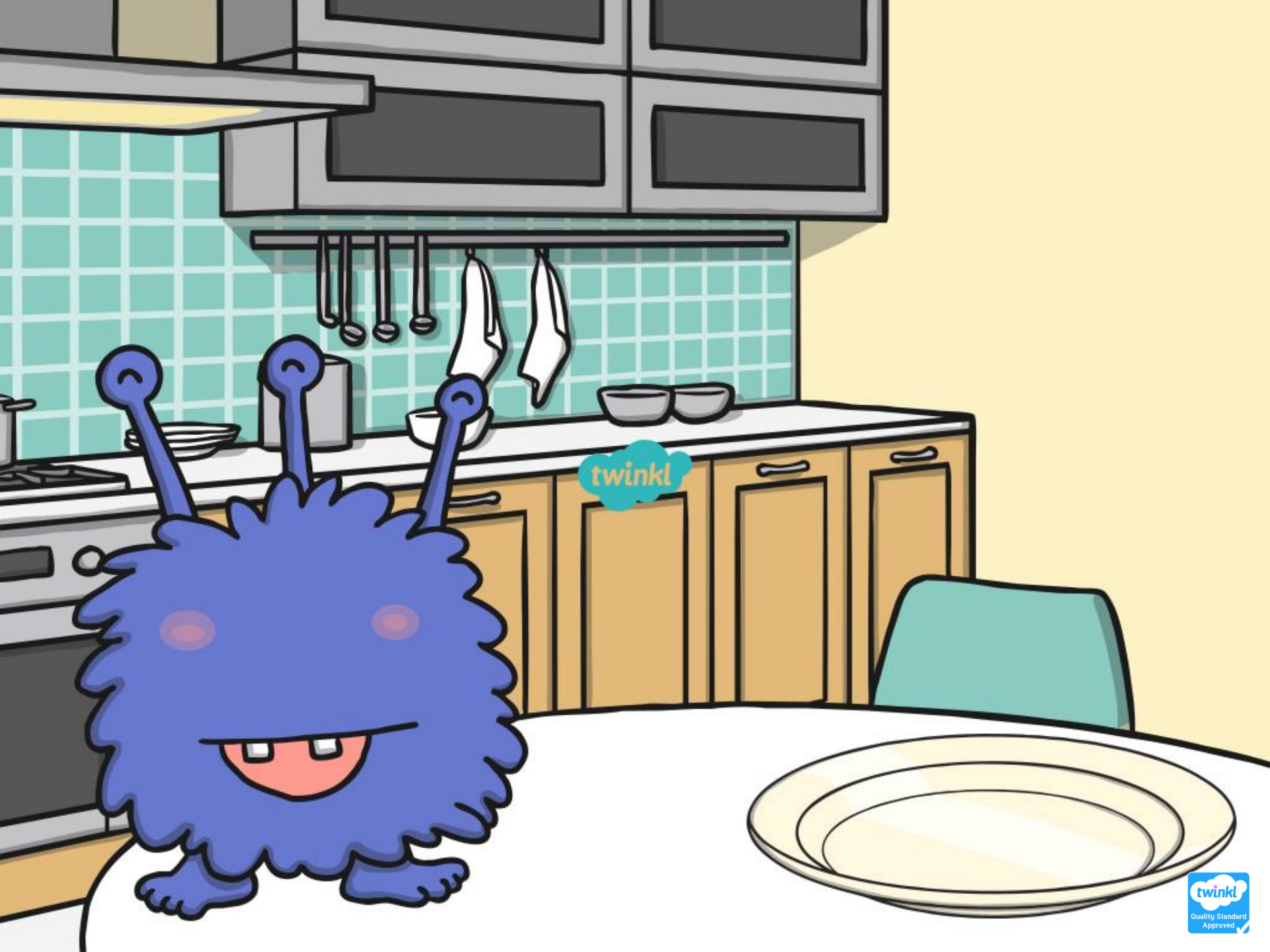
twinkl
twinkl
Quality Standard
Approved