Addition and Subtraction One-Step Problems

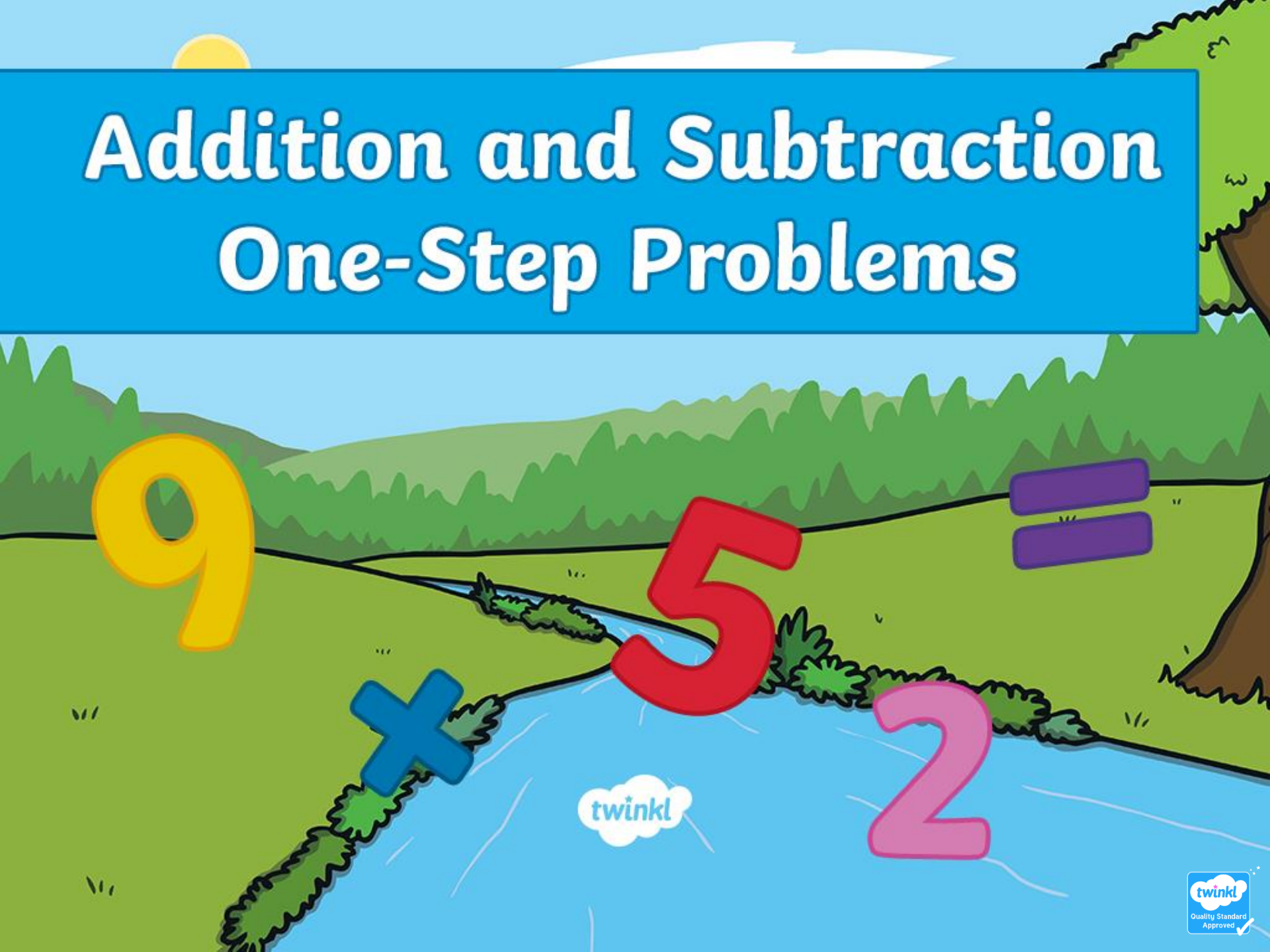

twinkl
Quality Standard Approved

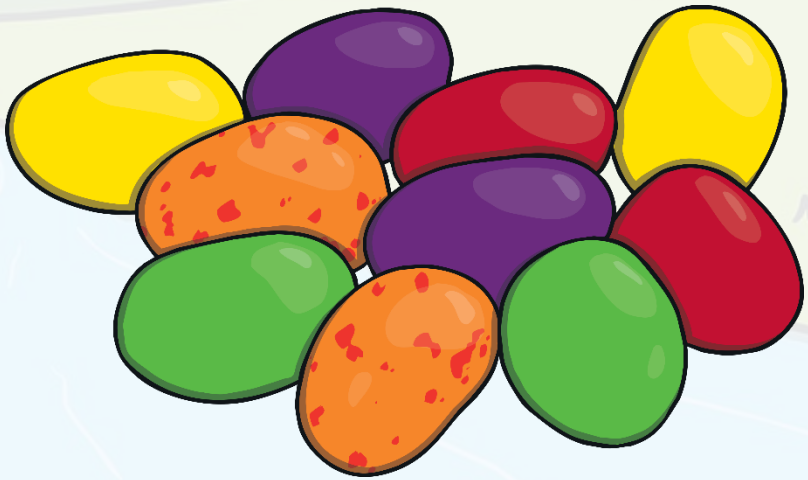

On Christmas Day, Johnny ate 12 sweets. Later that day, he ate 7 more sweets. How many did he eat altogether?

Click here for answer!

twinkl.com

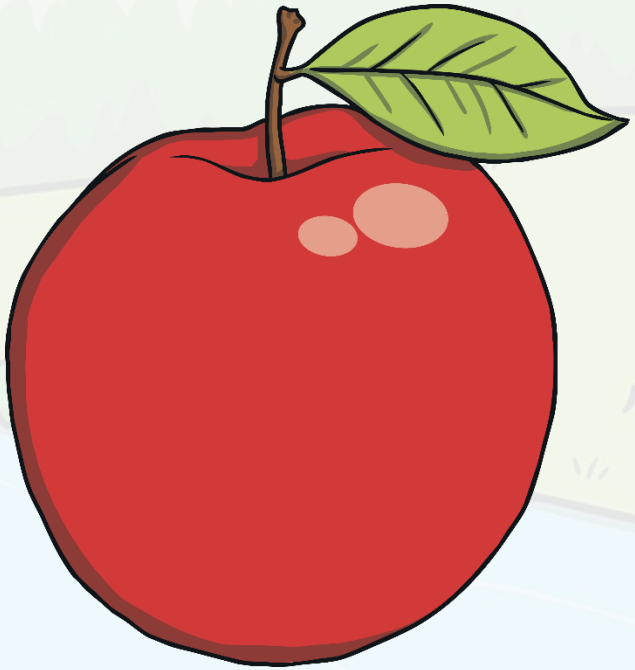

There were 9 apples on a tree. There were 21 apples on another tree.
How many apples were there on the two trees in total?

Click here for answer!

twinkl.com

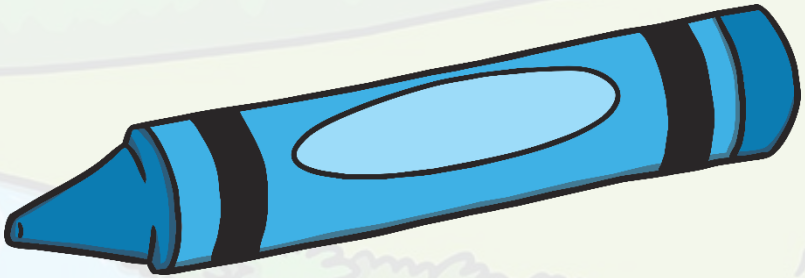

Aoife had 35 crayons. She lost 15 of them. How many crayons does Aoife have now?

Click here for answer!

twinkl.com

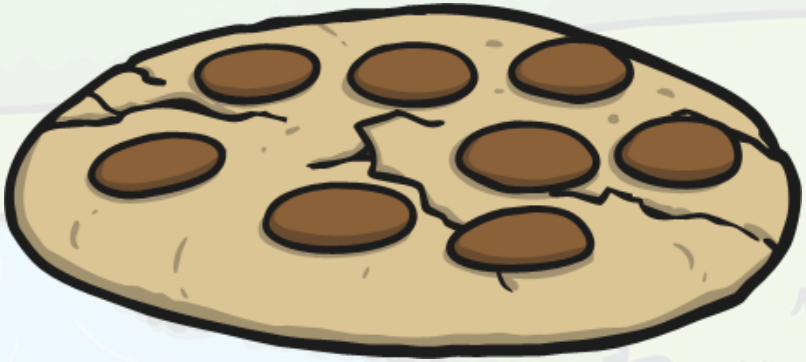

Ben baked 40 cookies for the school bake sale. Tara baked 22 cookies. How many cookies did they make altogether?

Click here for answer!

twinkl.com

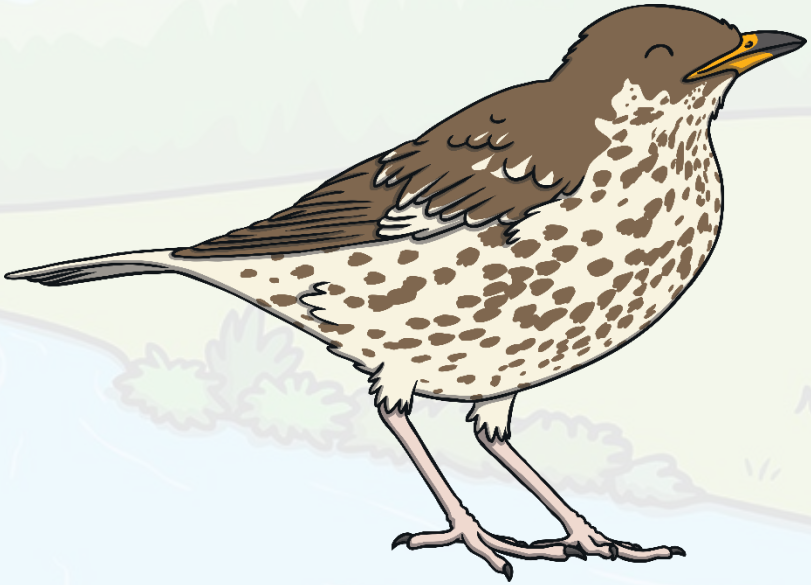

There are 27 birds in a field. Some more fly into the field. Now, there are 58 birds in the field.
How many more birds are there now?

Click here for answer!

twinkl.com

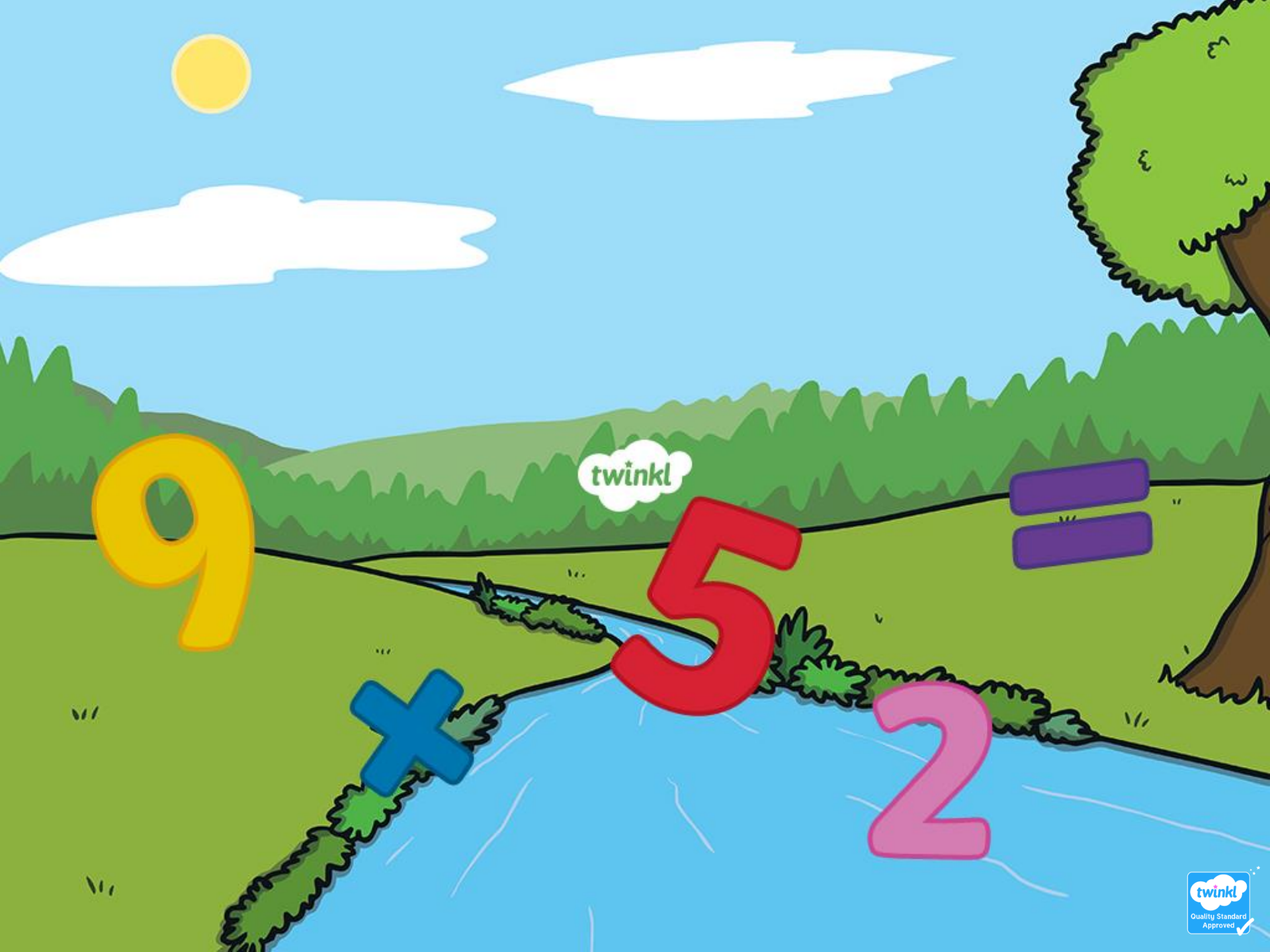
9
+
5
2
=
twinkl
twinkl
Quality Standard
Approved