One More or One Less

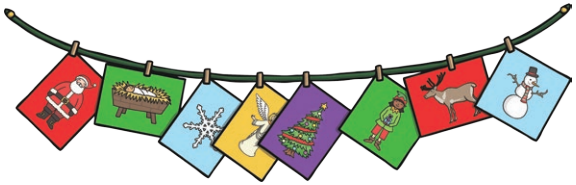

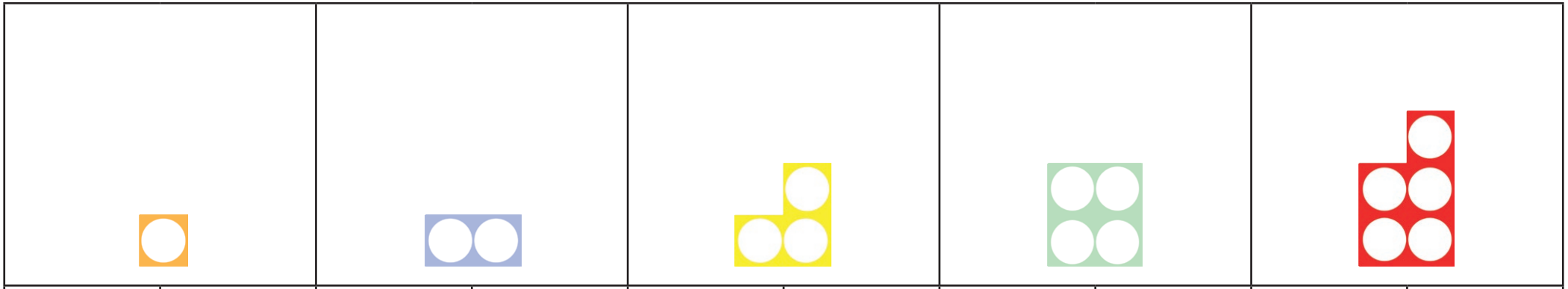

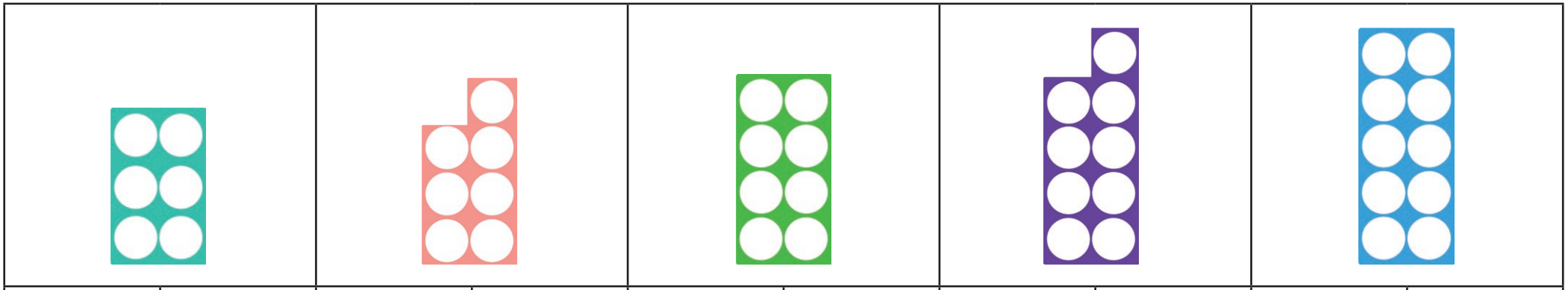

Can you write one more and one less than the number shapes?

One More or One Less **Answers**

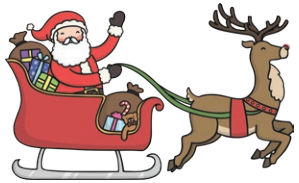

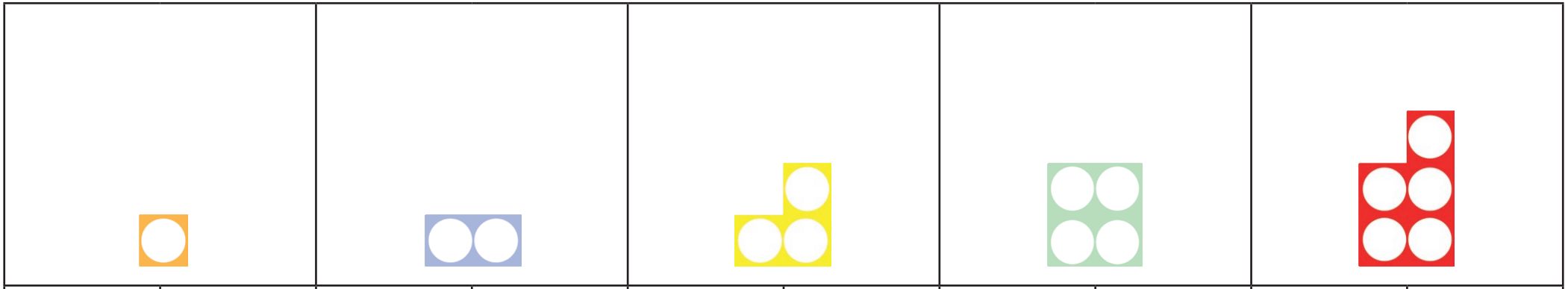

Can you write one more and one less than the number shapes?

0	2	1	3	2	4	3	5	4	6

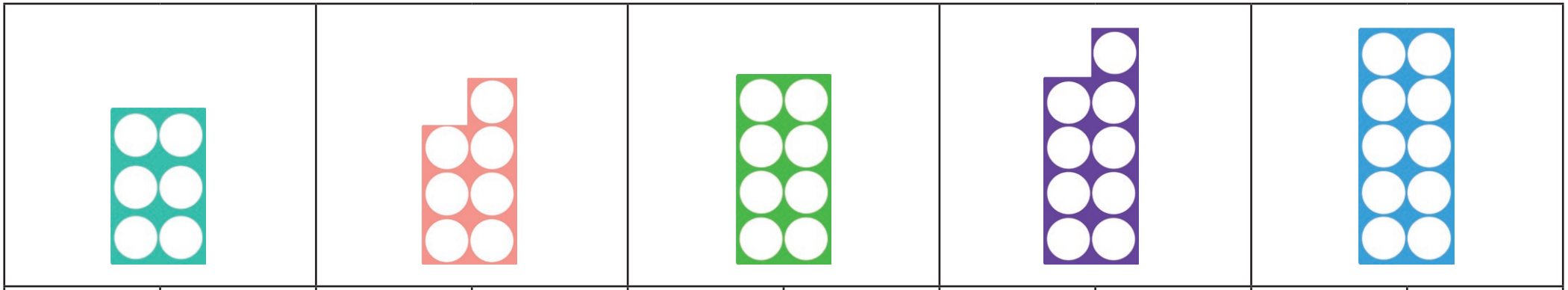

5	7	6	8	7	9	8	10	9	11