Toys Count and Graph

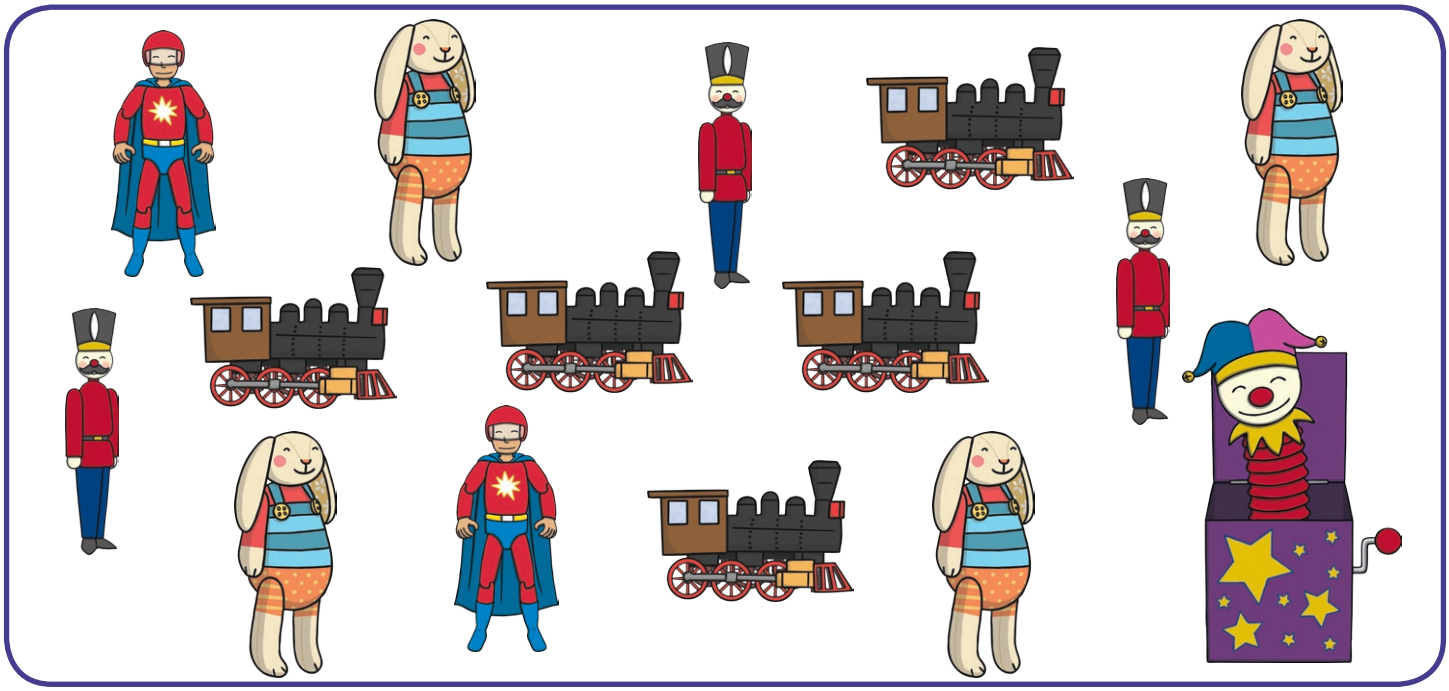

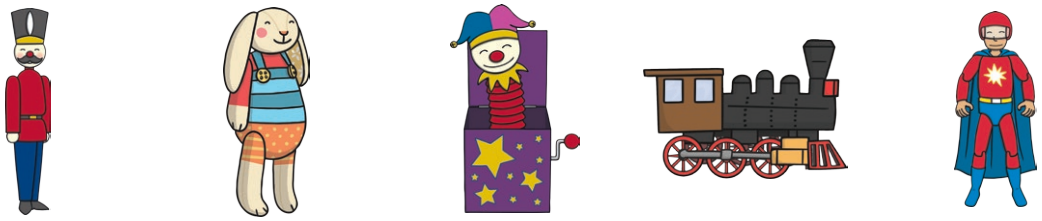

Count each of the toys and fill in the graph.

5					
4					
3					
2					
1					

Toys Count and Graph **Answers**

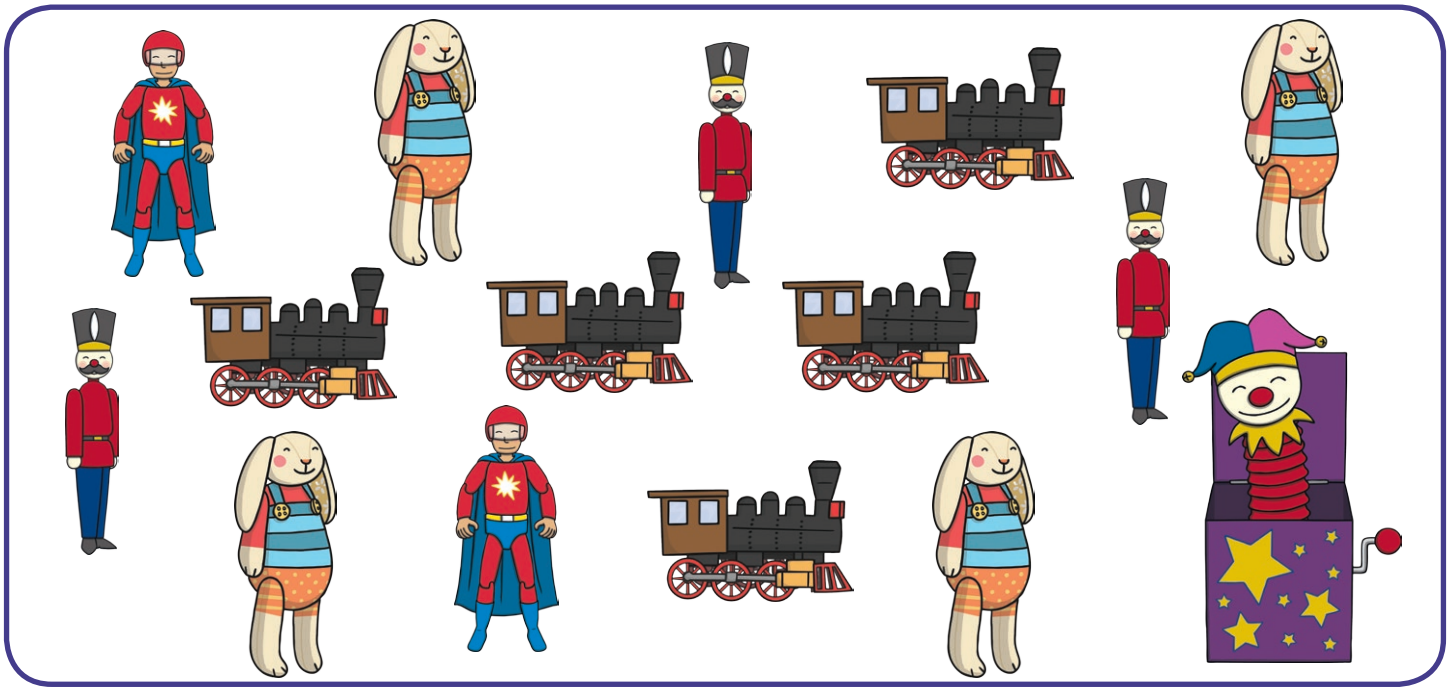

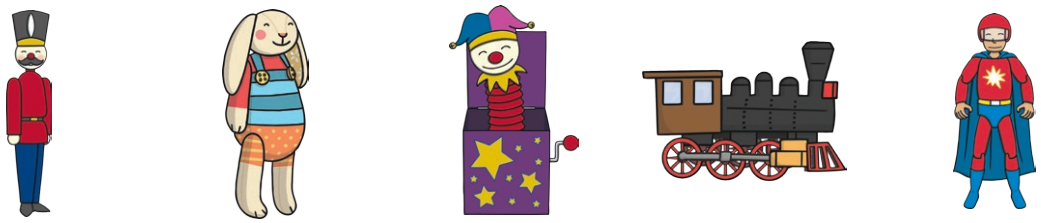

Count each of the toys and fill in the graph.

5					
4					
3					
2					
1					