Giraffe Measuring

How many cubes tall are the giraffes? Use your cubes to measure how tall the giraffes are.
Write the number of cubes in the correct box.

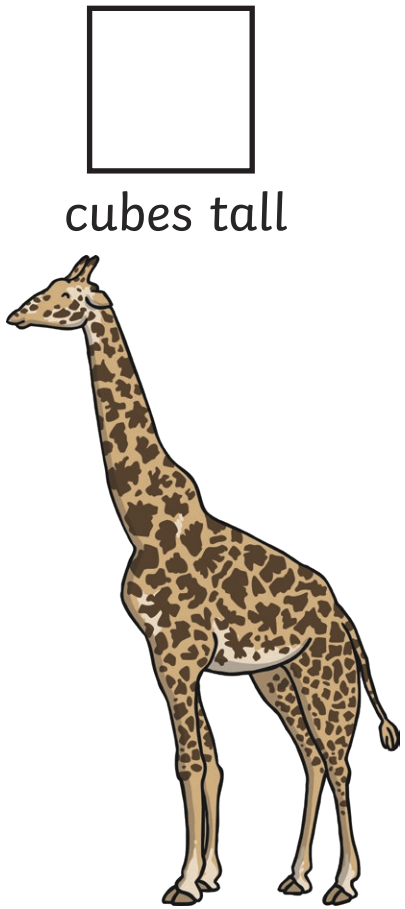

cubes tall

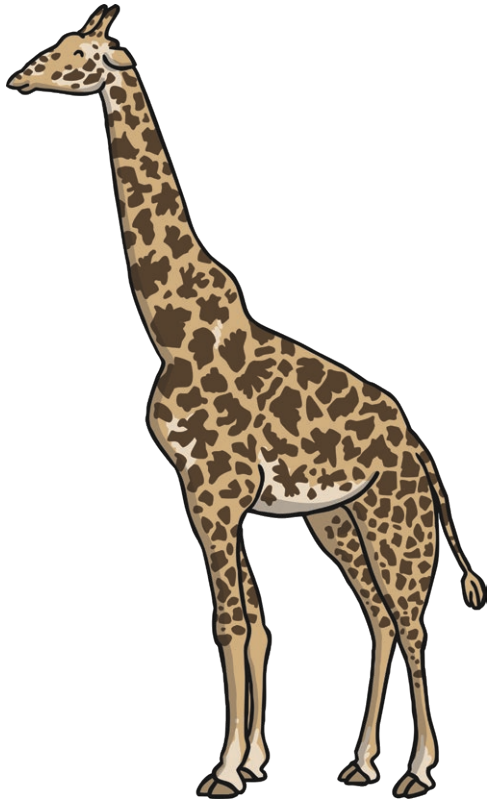

cubes tall

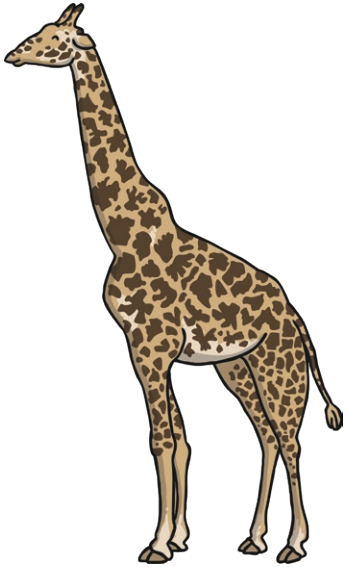

cubes tall

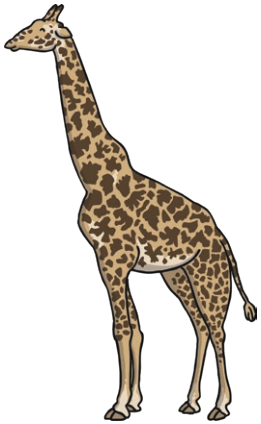

cubes tall

Ostrich Measuring

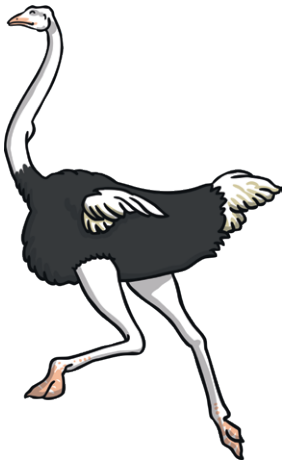

How many cubes tall are the ostriches? Use your cubes to measure how tall the ostriches are. Write the number of cubes in the correct box.

cubes tall

cubes tall

cubes tall

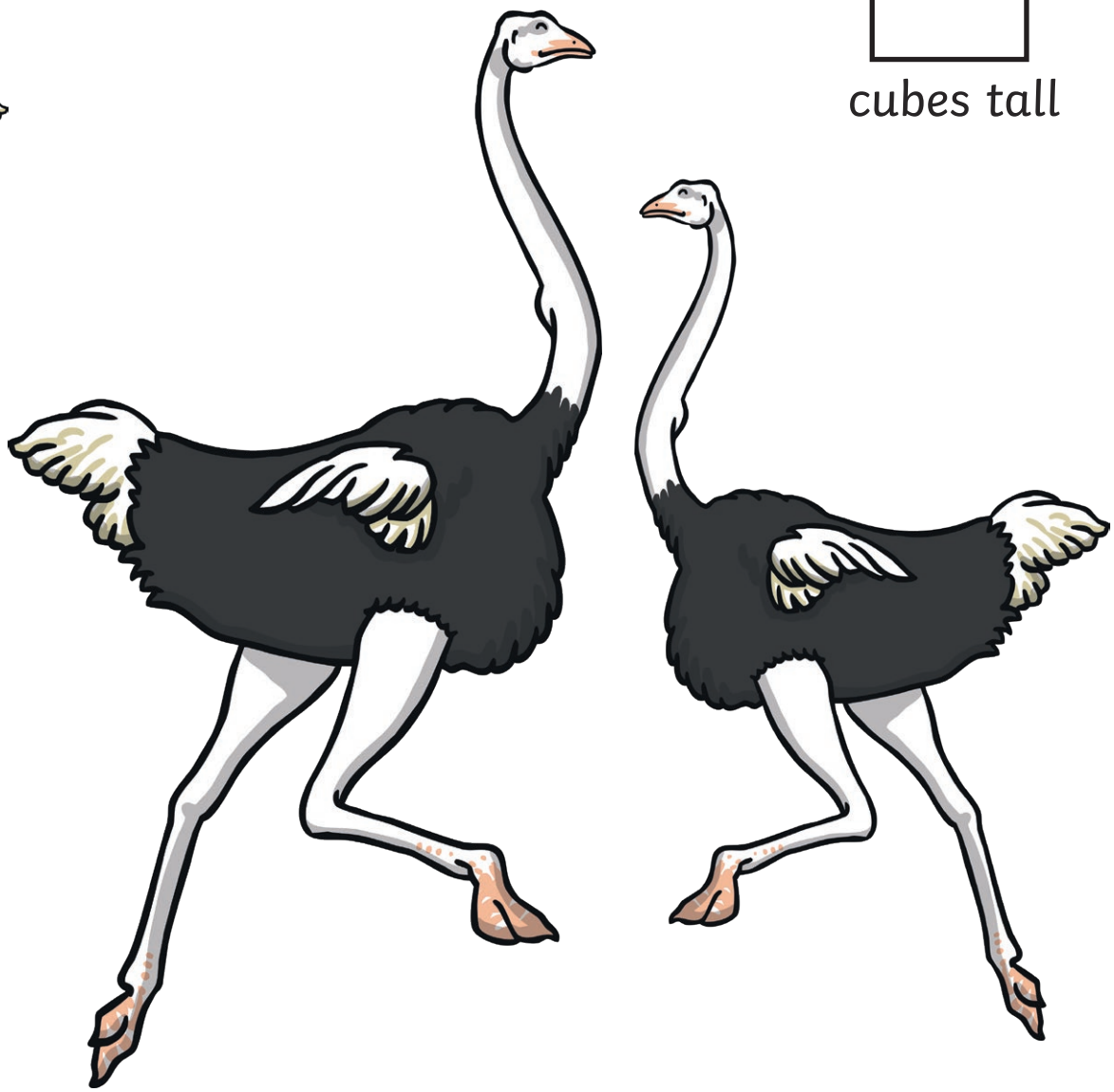

cubes tall

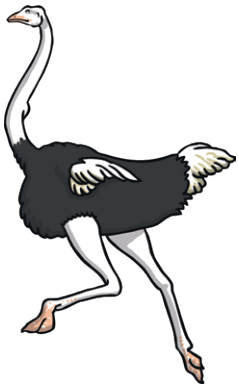

Camel Measuring

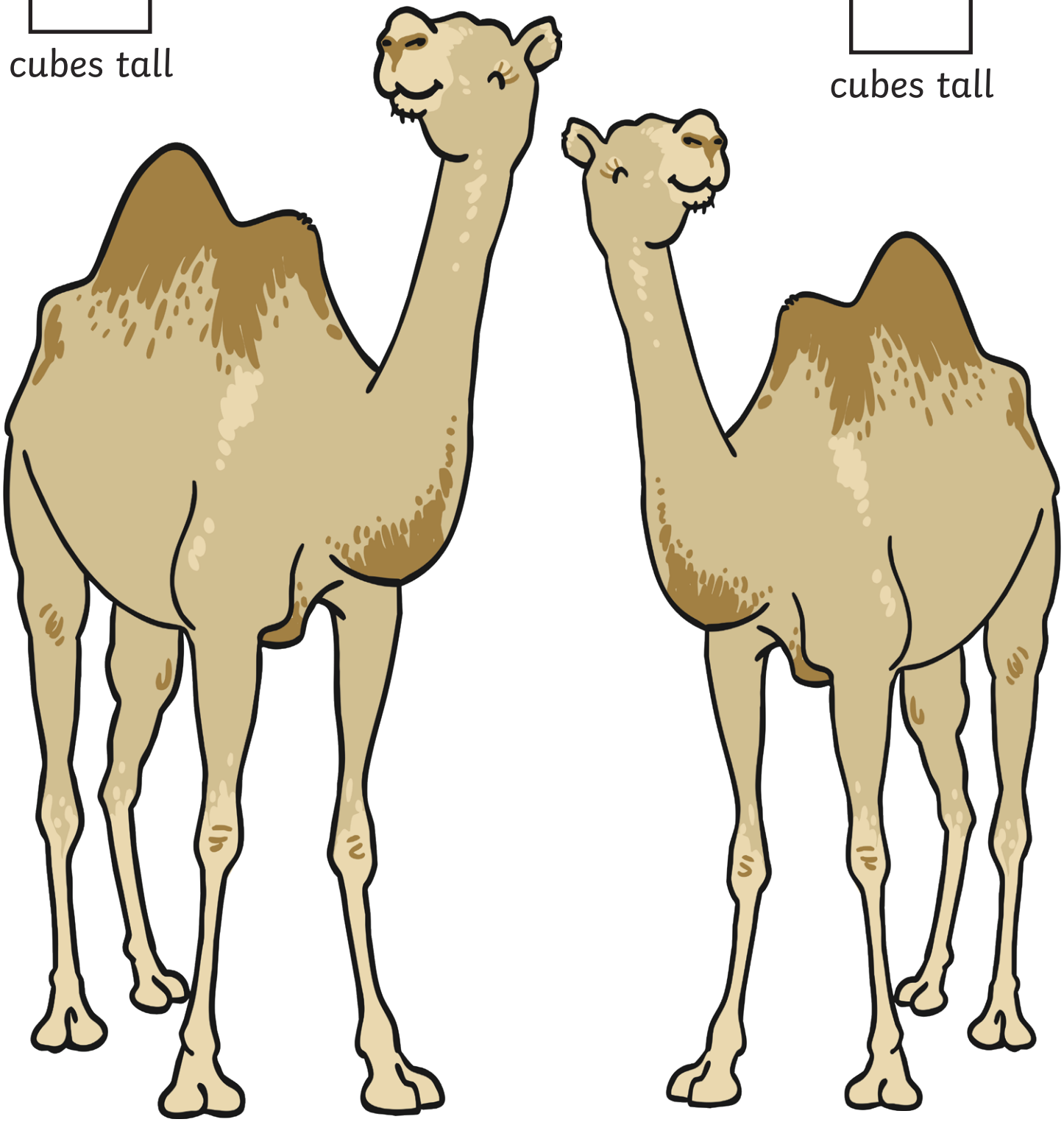

How many cubes tall are the camels? Use your cubes to measure how tall the camels are. Write the number of cubes in the correct box.

cubes tall

cubes tall

twinkl.co.uk

Camel Measuring

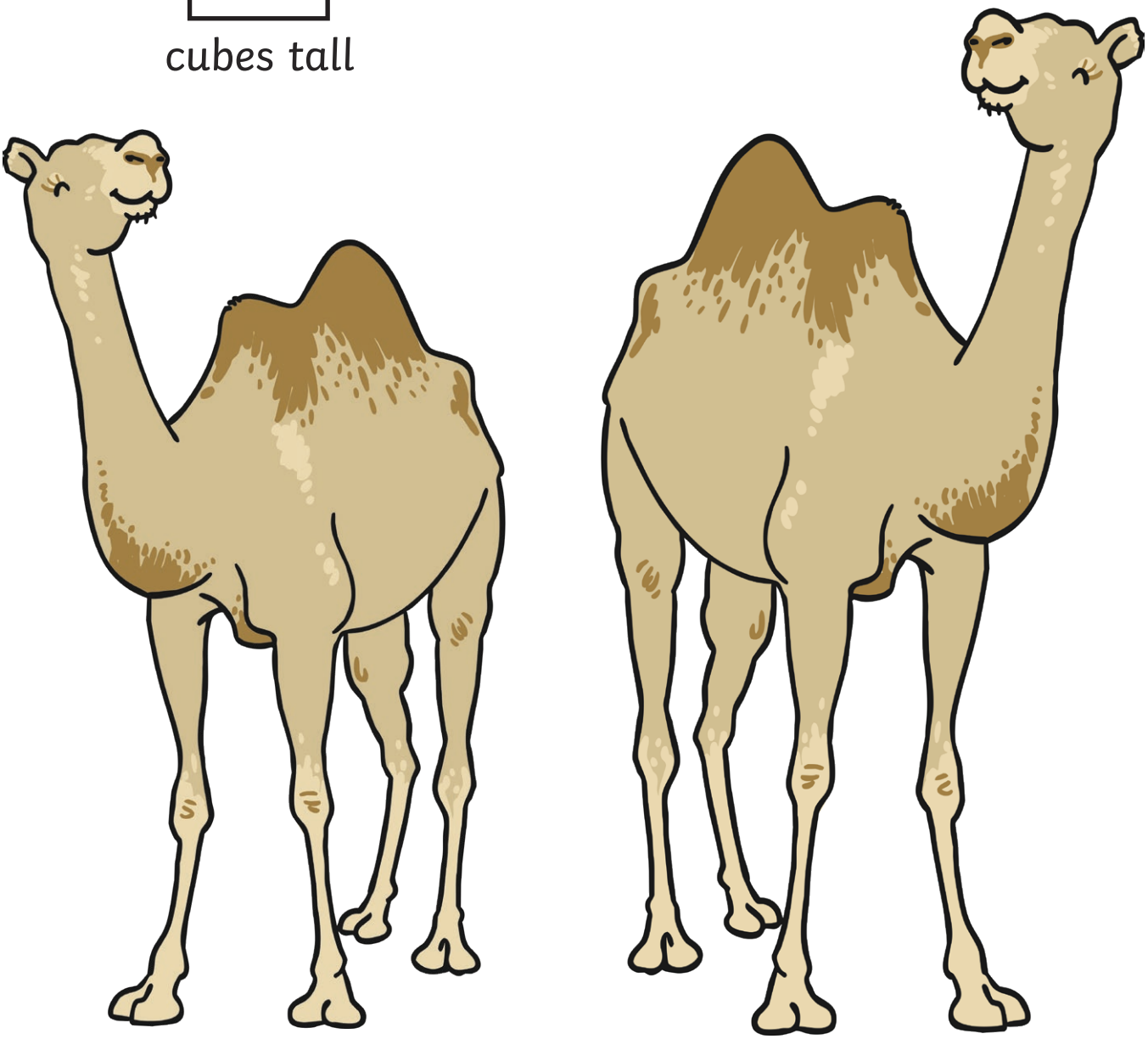

How many cubes tall are the camels? Use your cubes to measure how tall the camels are. Write the number of cubes in the correct box.

cubes tall

cubes tall

twinkl.co.uk