Pirates I Spy and Add to 20 **Answers**

Count the number of each type of pirate item needed in the addition number sentence. Write the numbers in the boxes to create and then solve an addition number sentence.

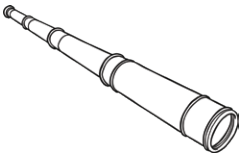

7 + 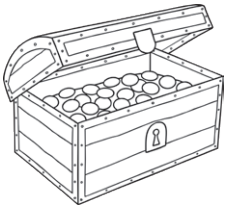 5 = 12

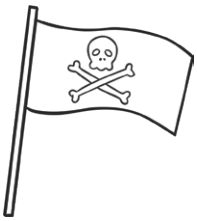

10 + 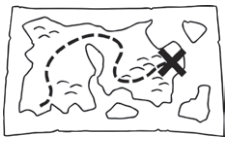 3 = 13

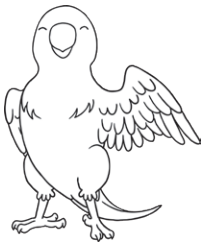

15 + 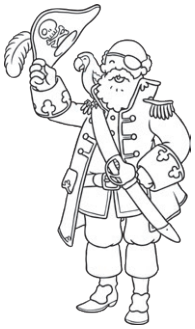 1 = 16

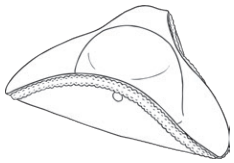

12 + 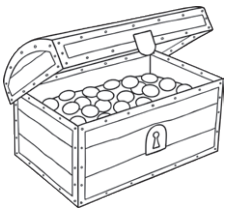 5 = 17

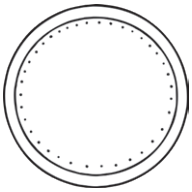

18 + 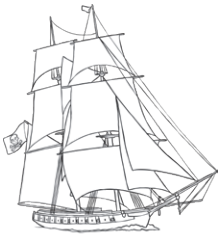 2 = 20